وزارة التربية
الإدارة العامة لمنطقة الأحمدي التعليمية
مدرسة هدية الابتدائية بنين

هدية
نحو الإبداع و التميز

• الوحدة (٣)

للصف الأول

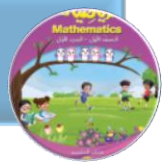

إعداد المعلمة
• أ. حميدة الشمري

إشراف رئيسة القسم
• أ. شيمه المطيري

• مقارنة الأعداد

بند (٣-١)

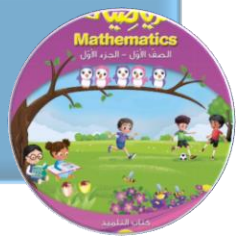

صل لتقارن بين العددين بوضع < أو > أو =

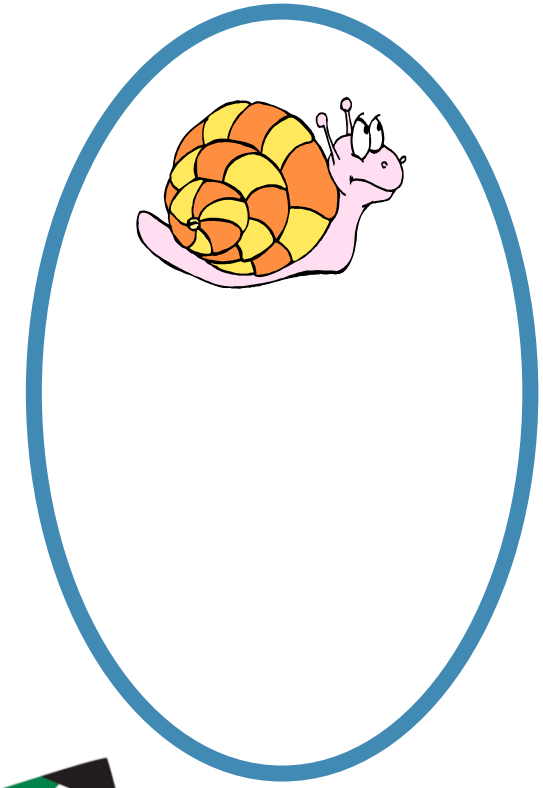

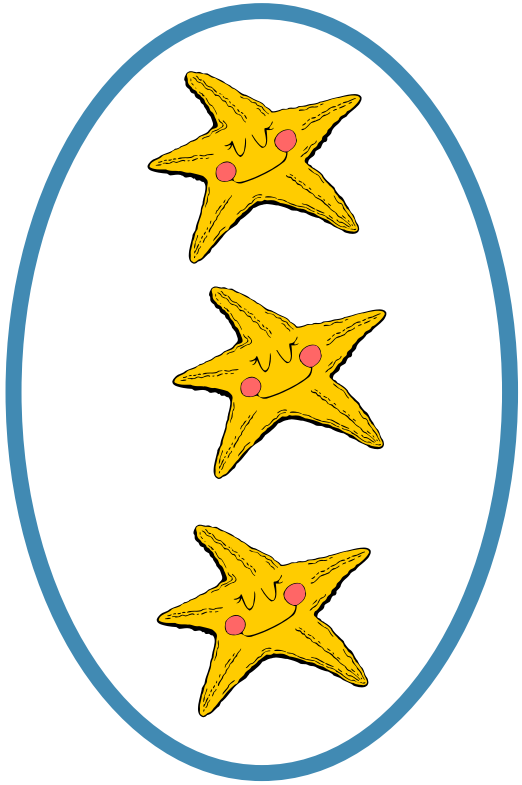

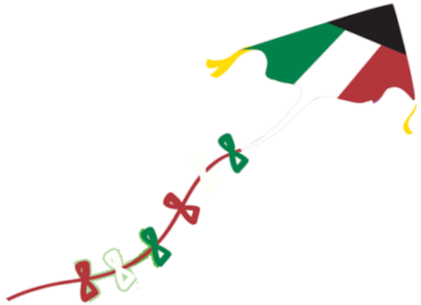

١ ○ ٣

صل لتقارن بين العددين بوضع < أو > أو =

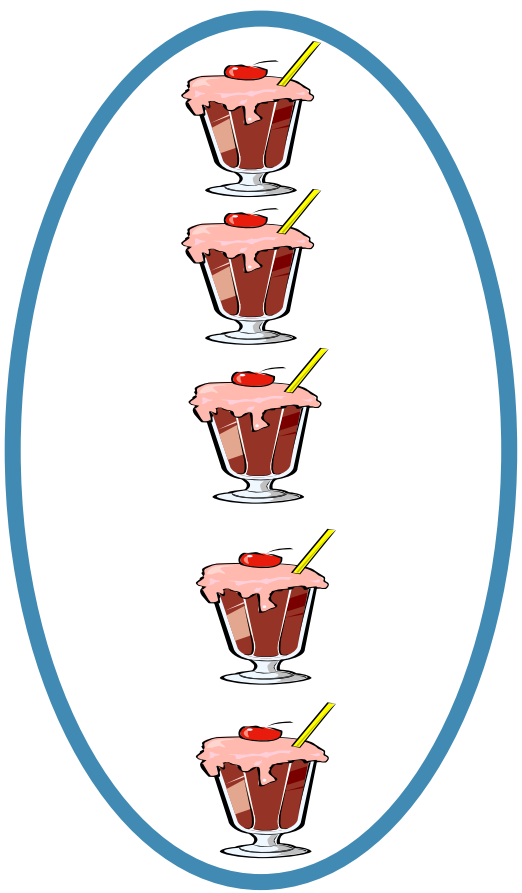

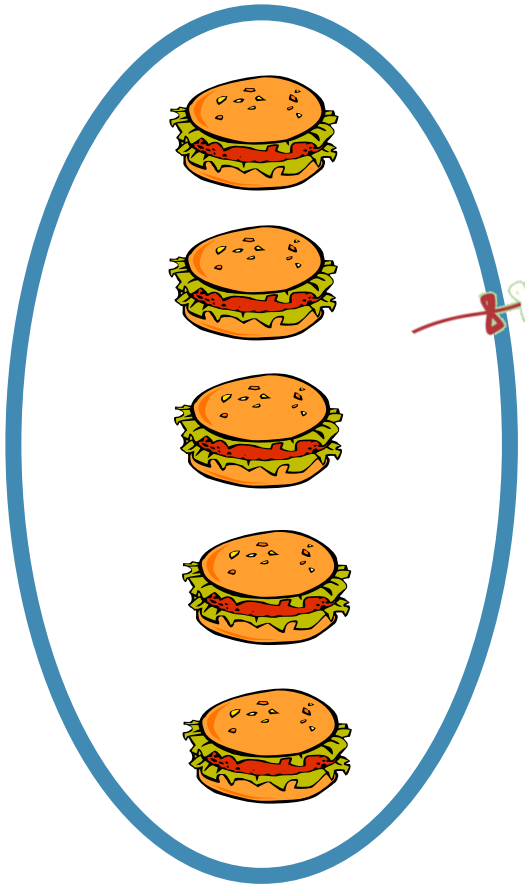

٥ ٥

صل لتقارن بين العددين بوضع < أو > أو =

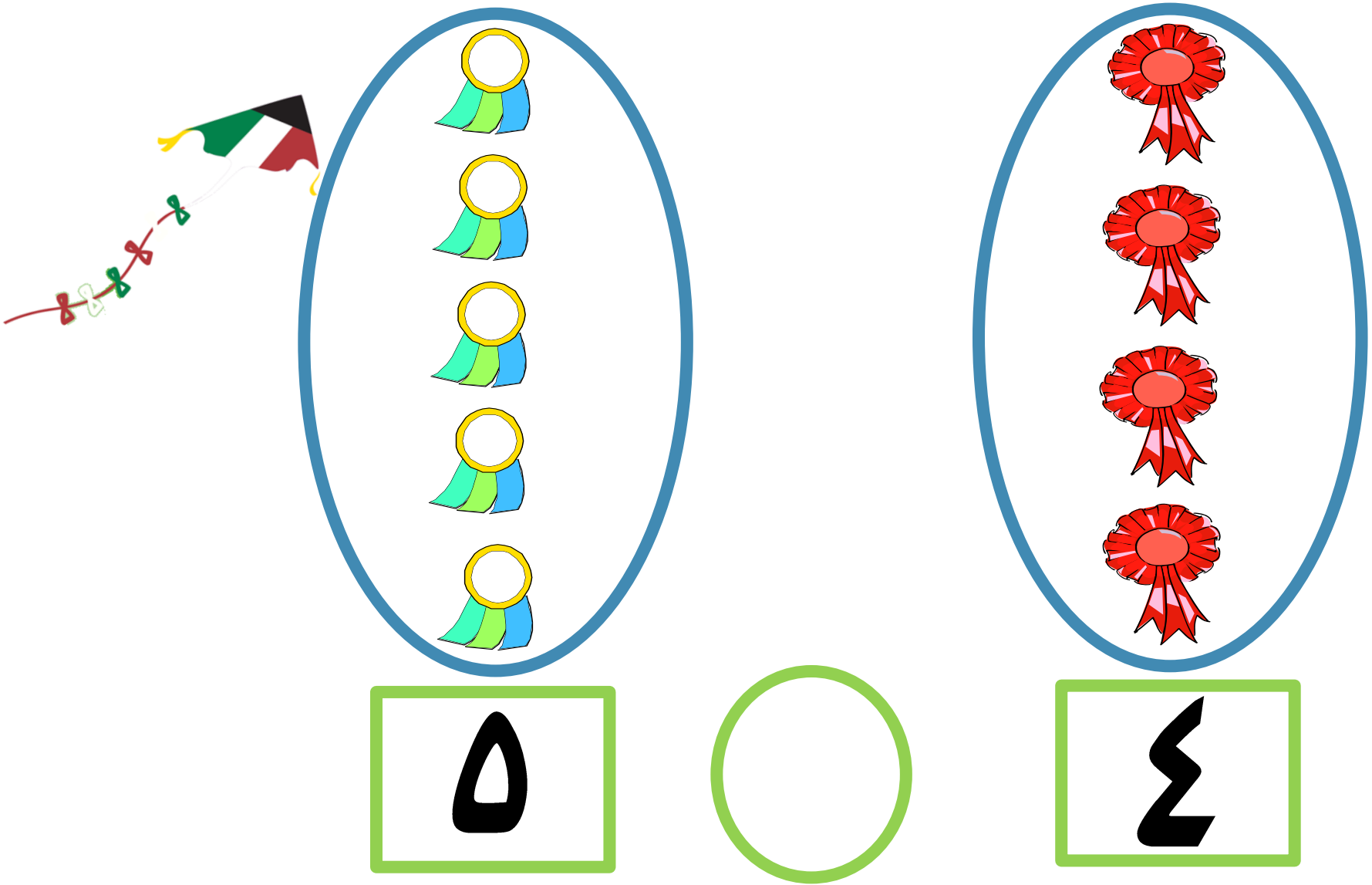

صل لتقارن بين العددين بوضع < أو > أو =

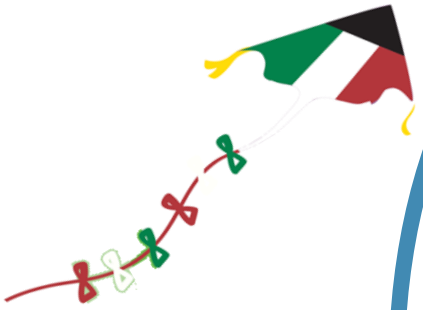

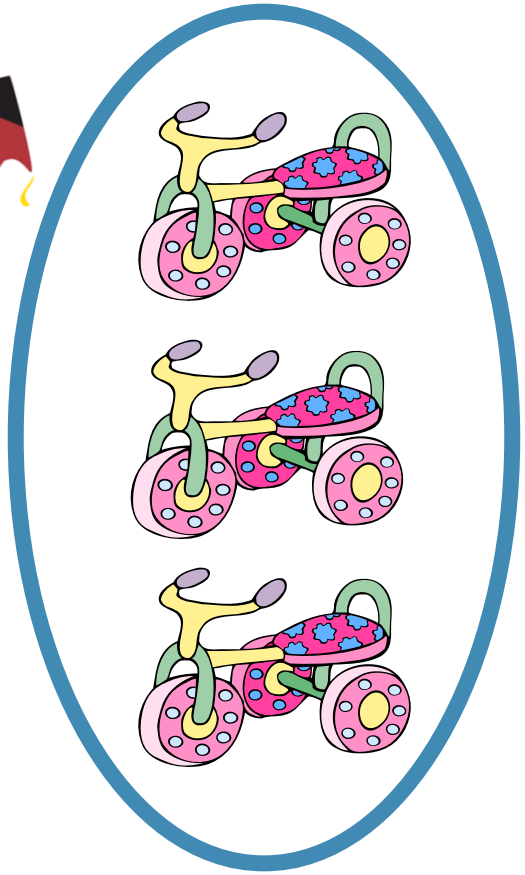

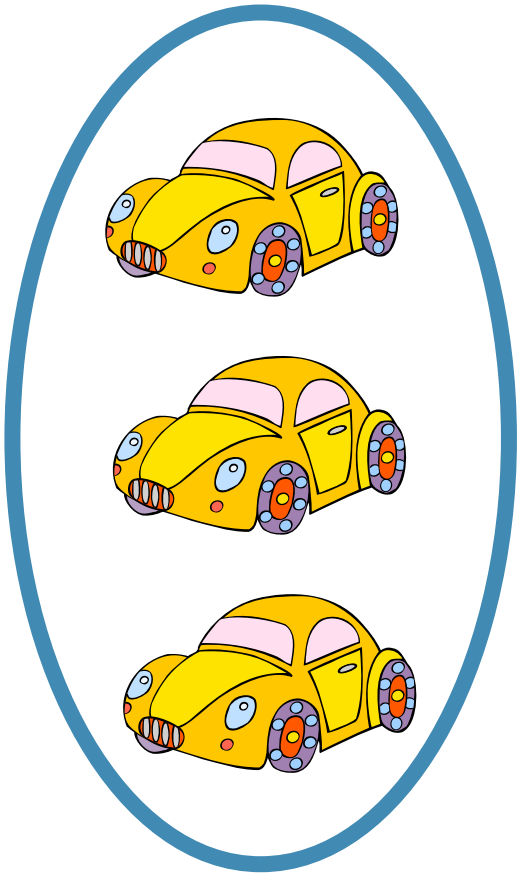

٣ ○ ٣

أكمل لتحصل على عبارة صحيحة

٢ < □

٢ > □

٤ > □

٤ = □

ارسم عناصر المجموعة الأخرى لتحقق العلاقة

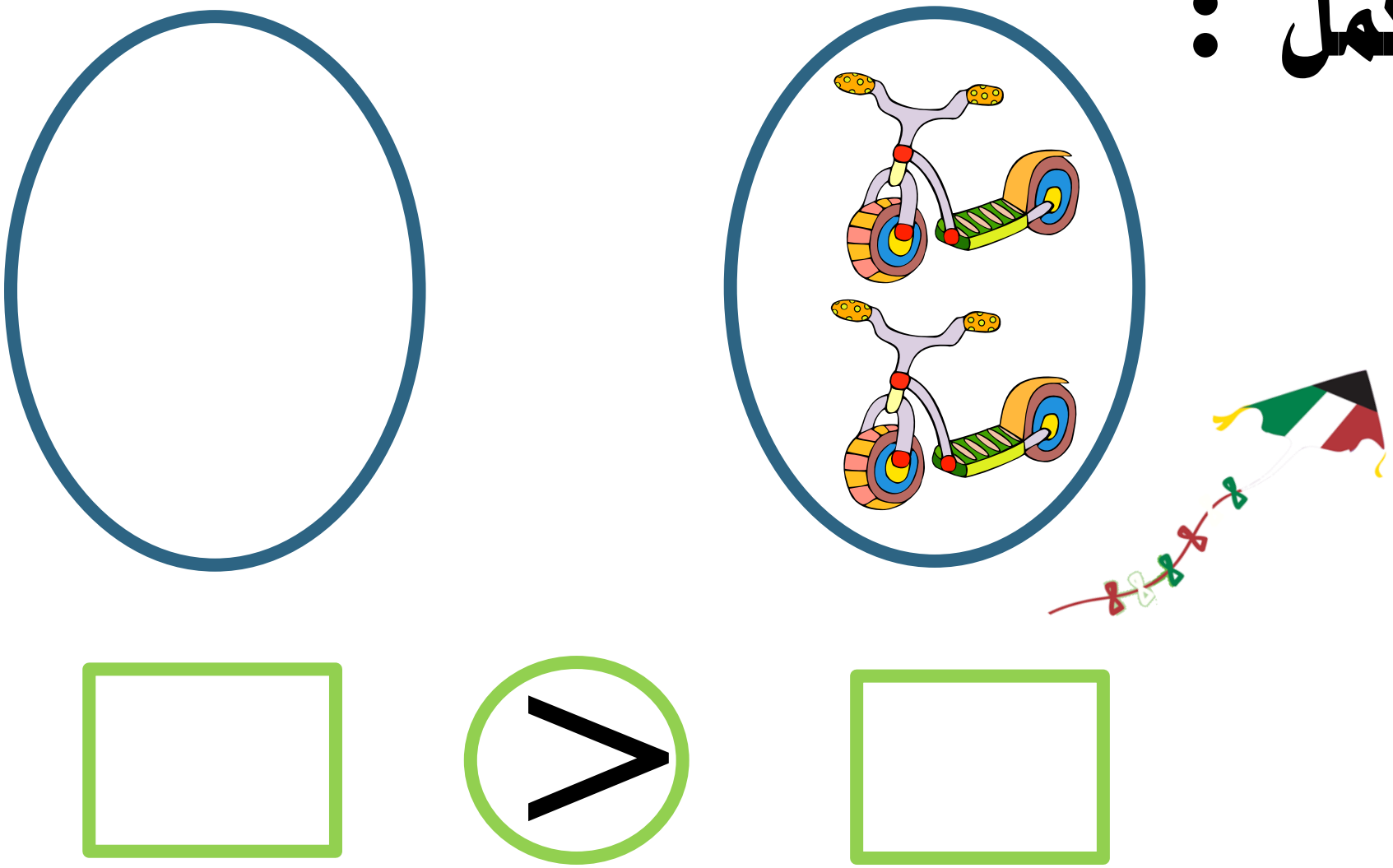

أكمل :

ارسم عناصر المجموعة الأخرى لتحقق العلاقة

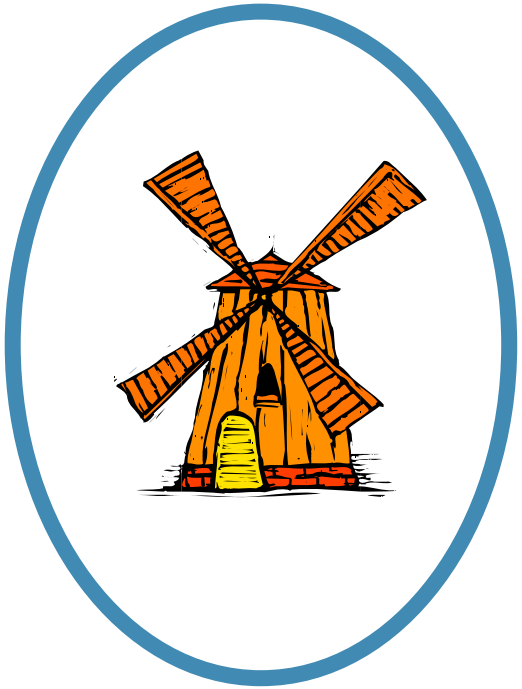

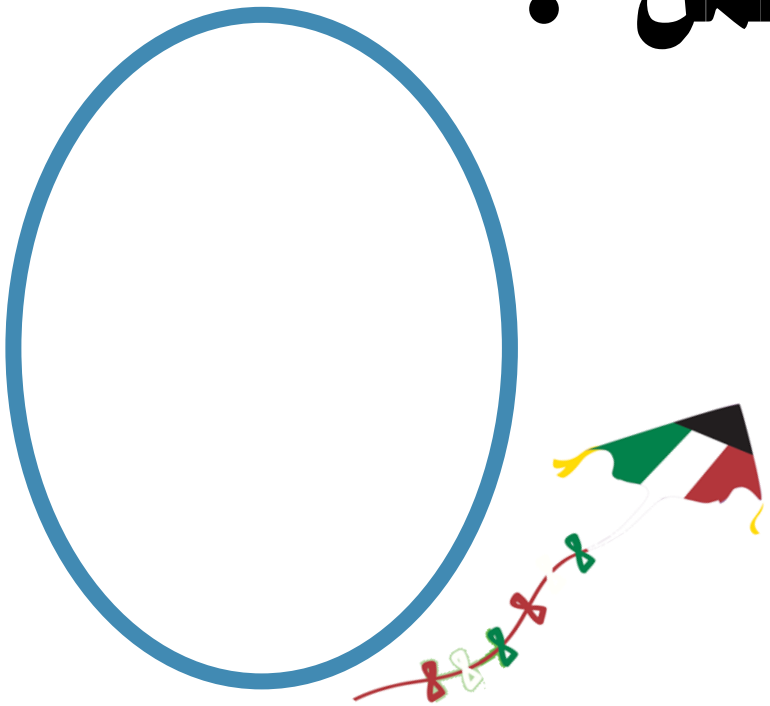

أكمل :

$\square \quad < \quad \square$

ارسم عناصر المجموعة الأخرى لتحقق العلاقة

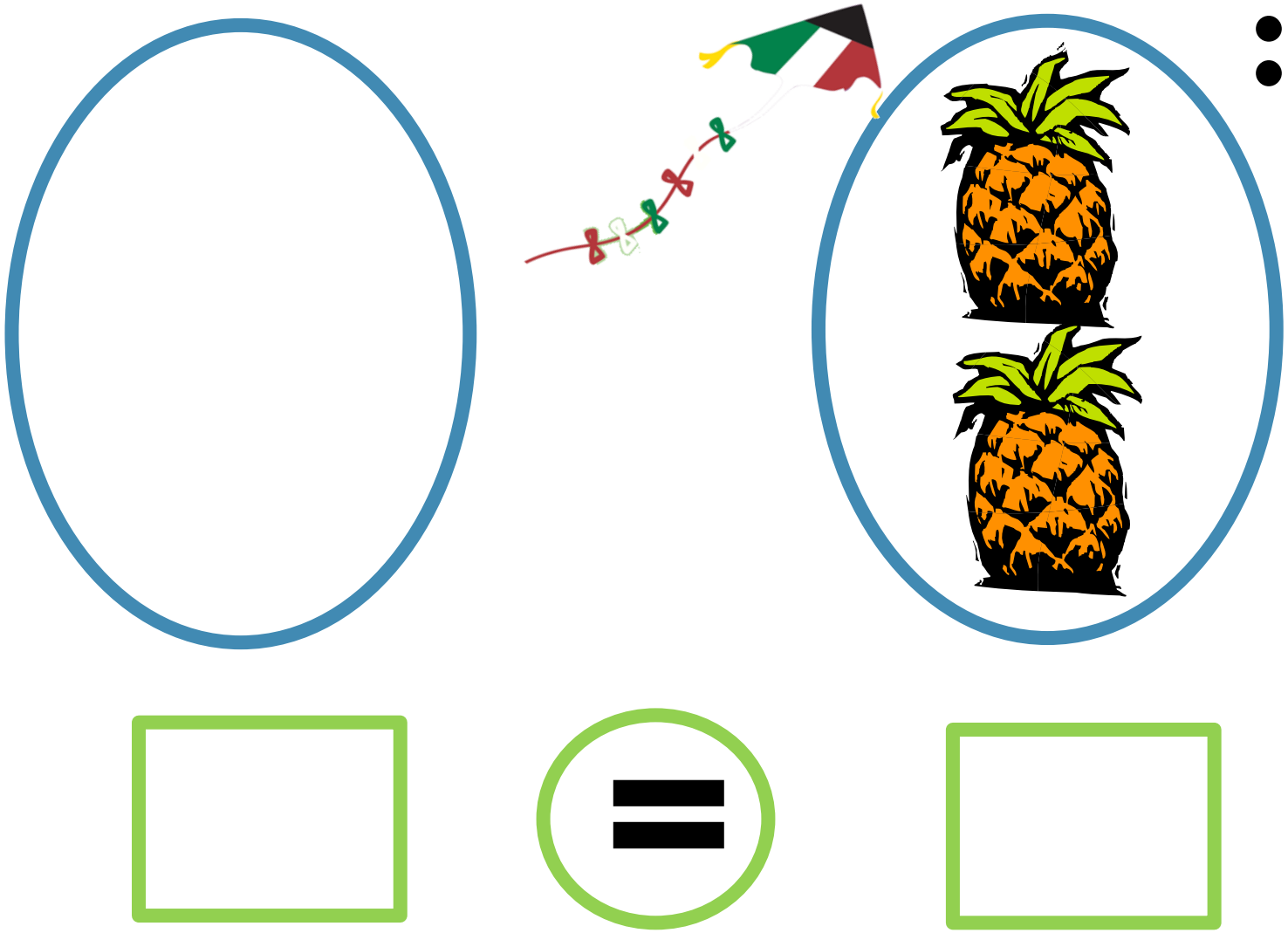

أكمل :

العدد ٦

بند (٣-٢)

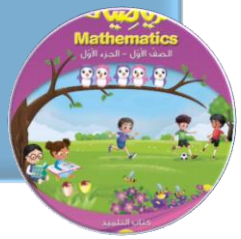

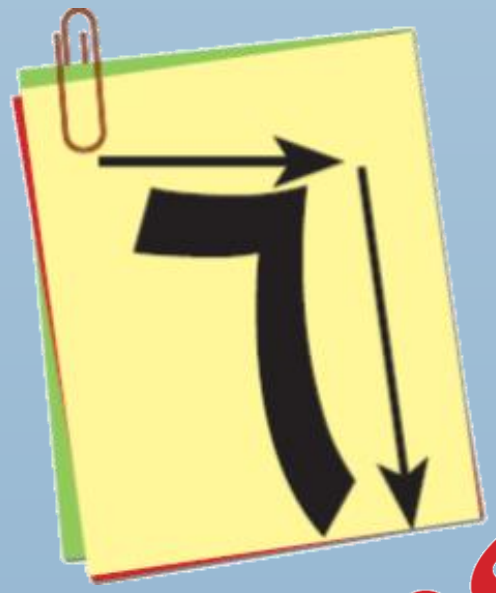

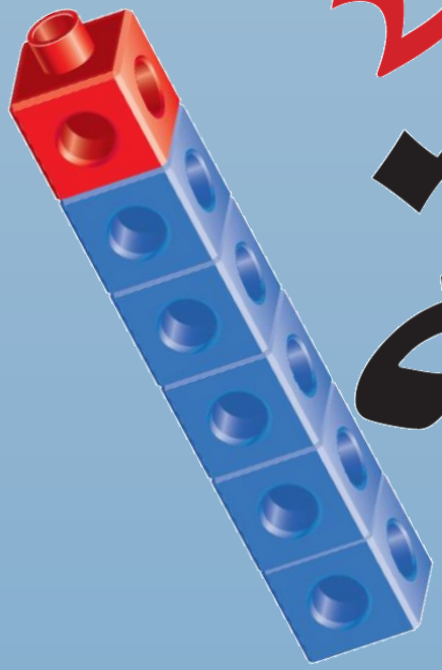

سَتّة

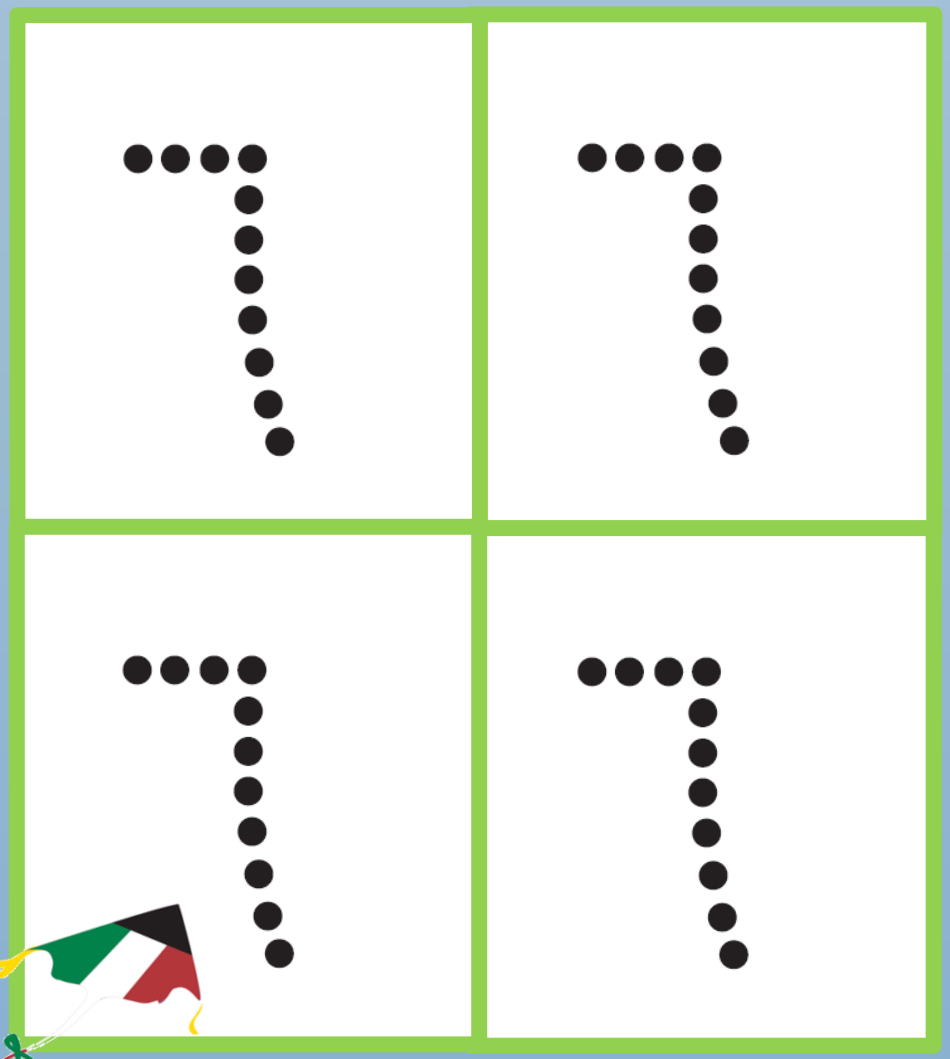

لون ٦ لتكون نمطاً مسخدماً لونين فقط

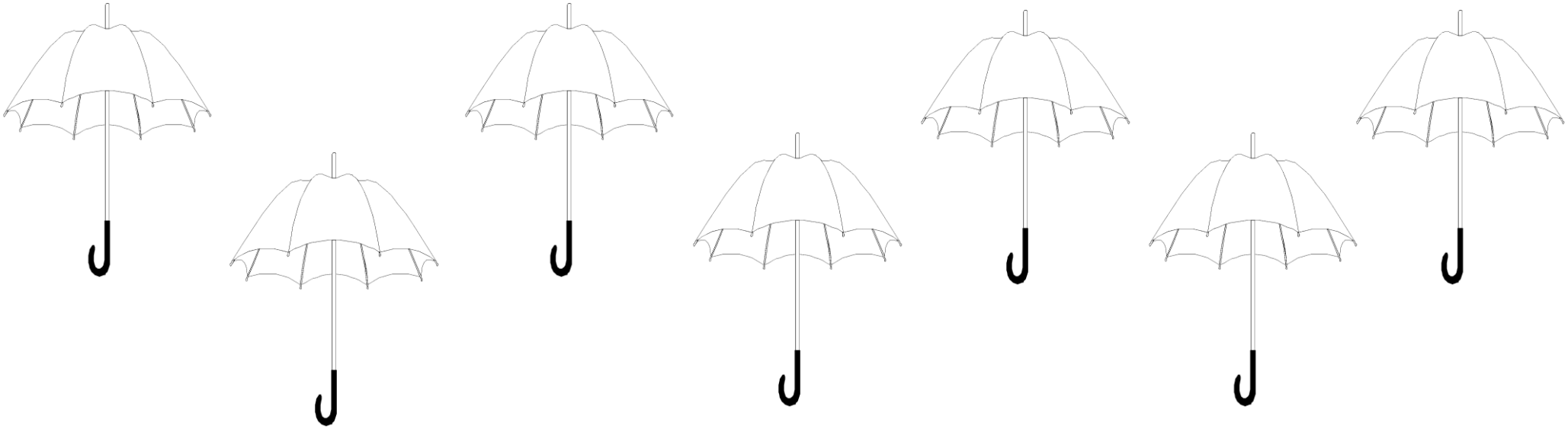

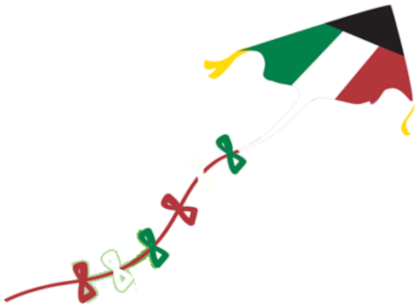

أكمل

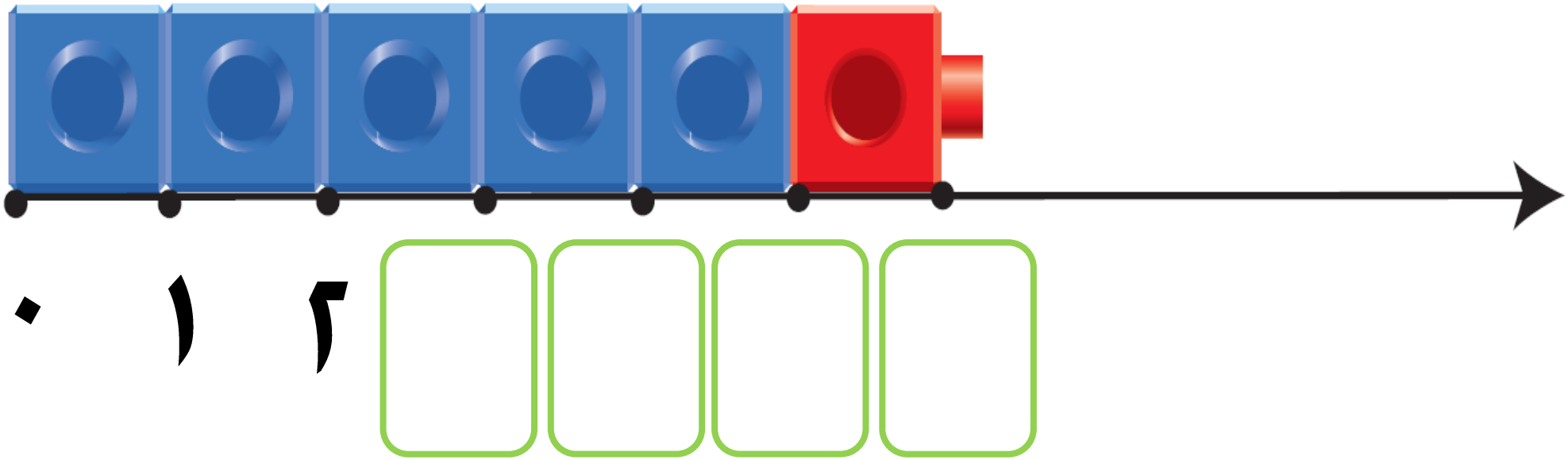

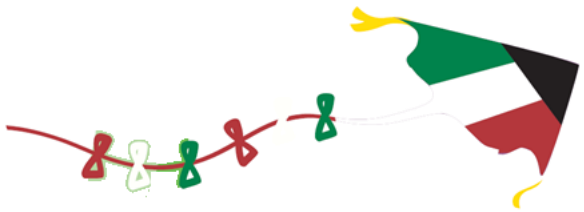

استكمل رسم العناصر بحسب العدد الموضح

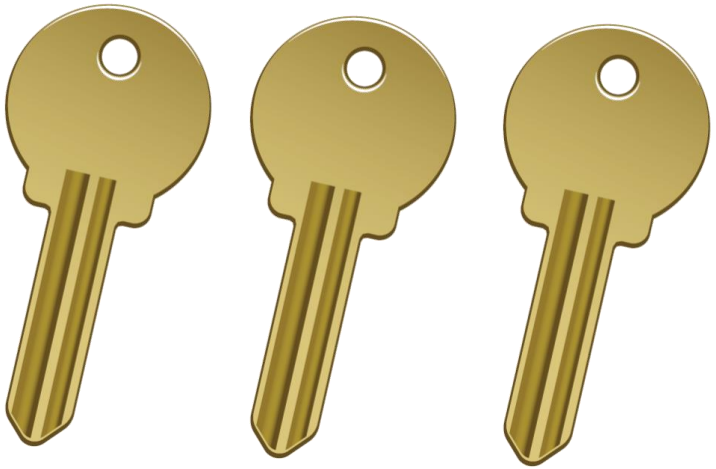

٦

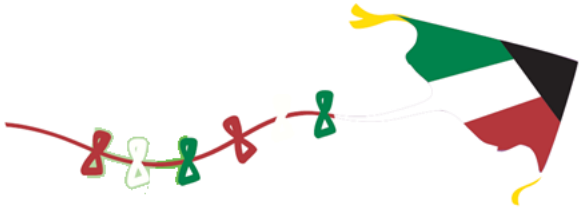

استكمل رسم العناصر بحسب العدد الموضح

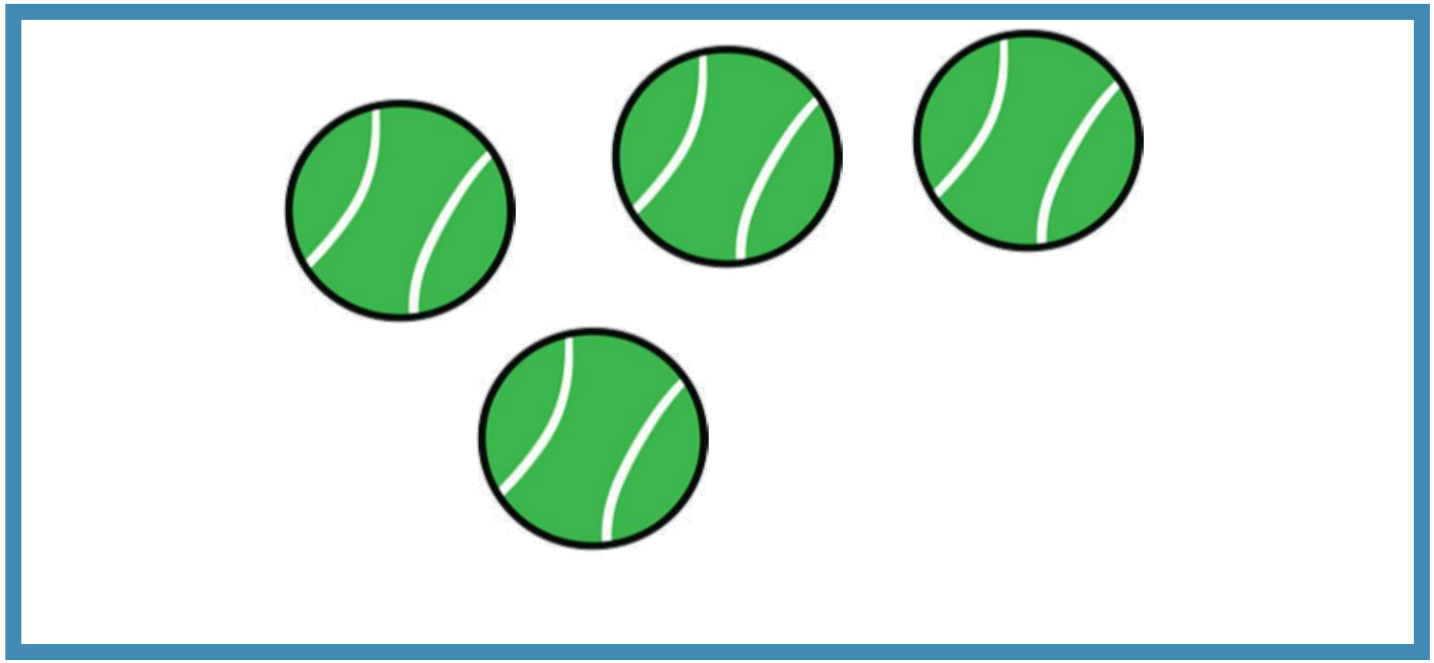

٦

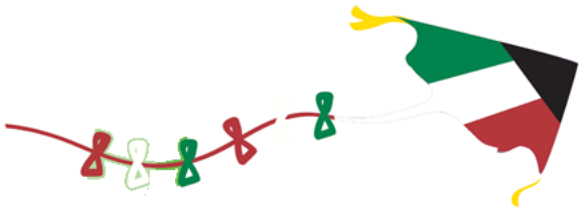

العدد ٧

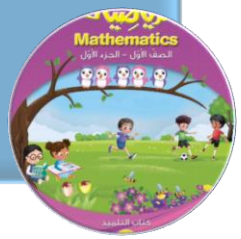

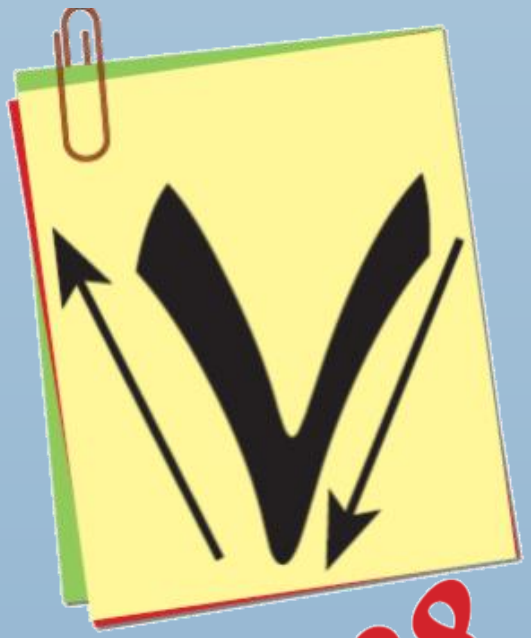

بند (٣-٣)

سَبْعَة

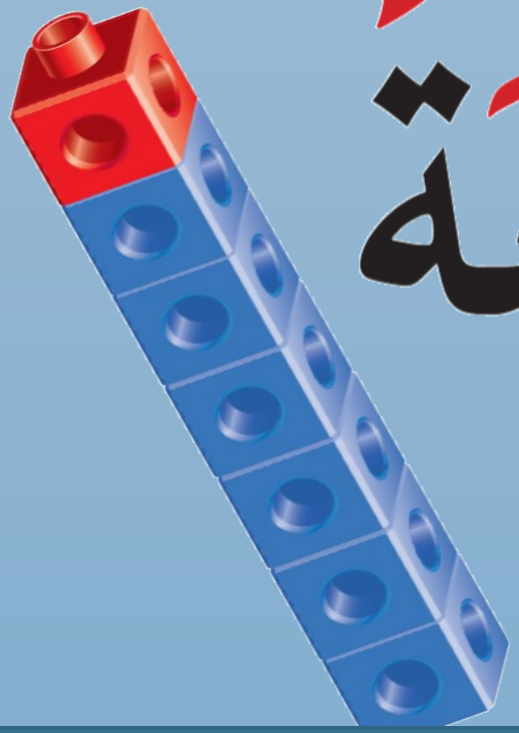

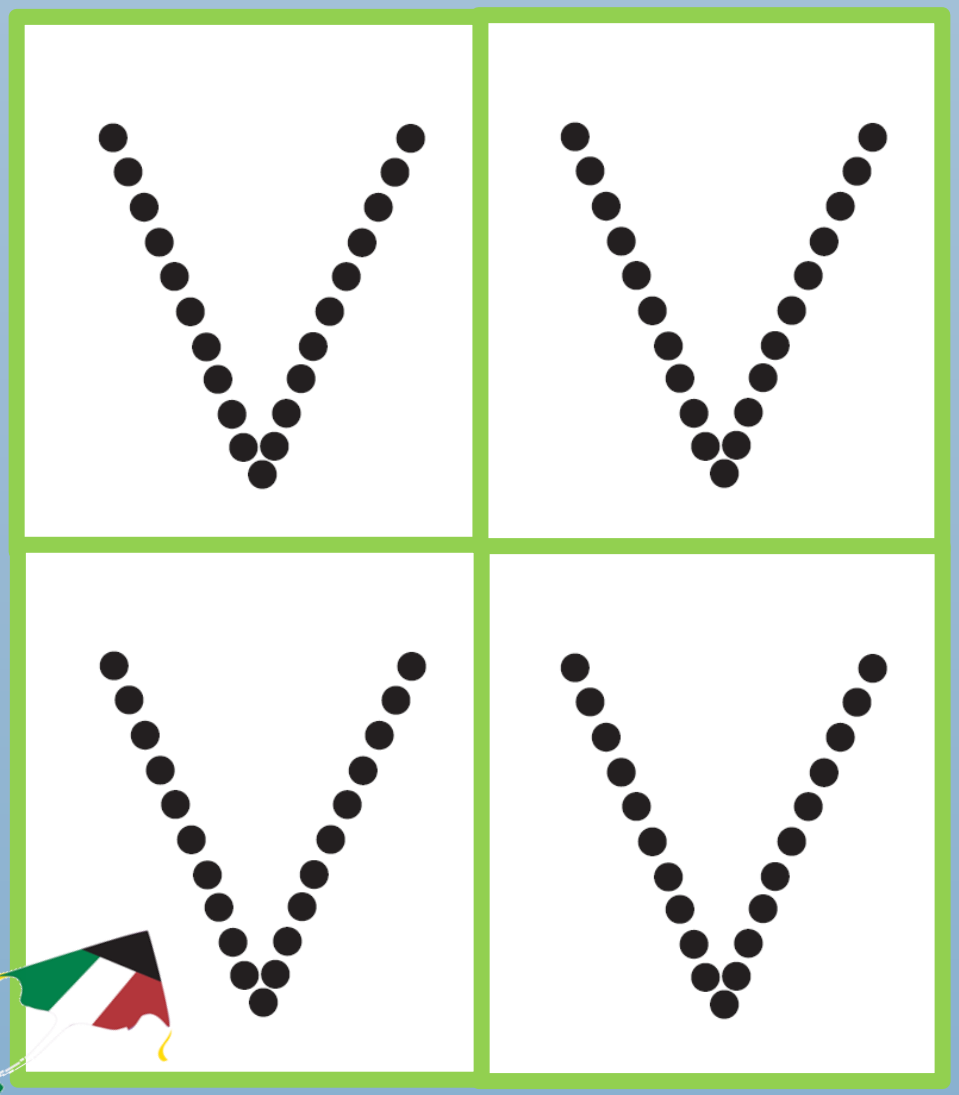

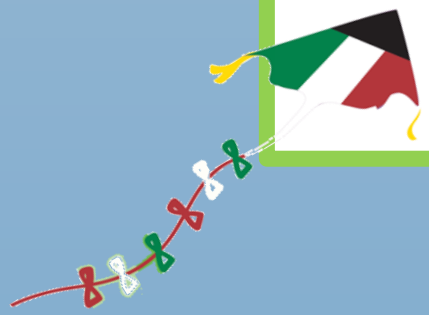

وضعت ليلى ٧ 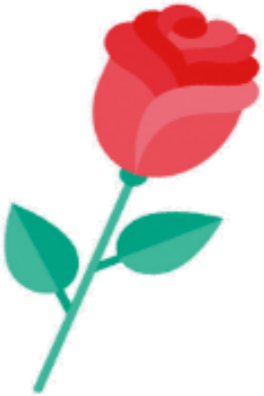 في . 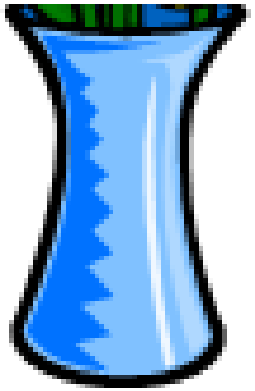

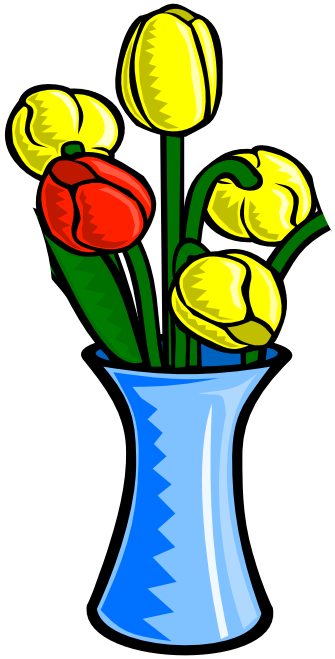

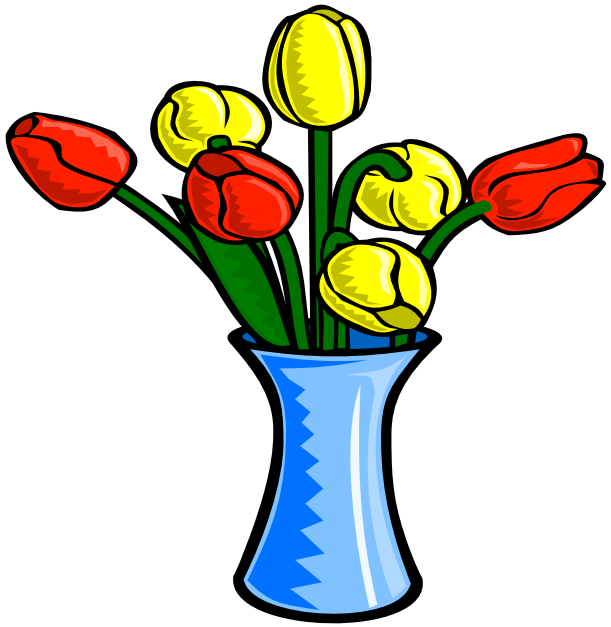

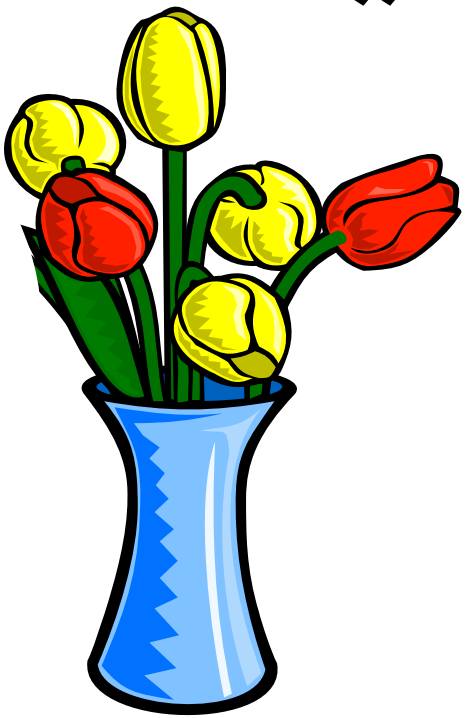

هيا نساعدها في تحويط المزهرية .

أكمل

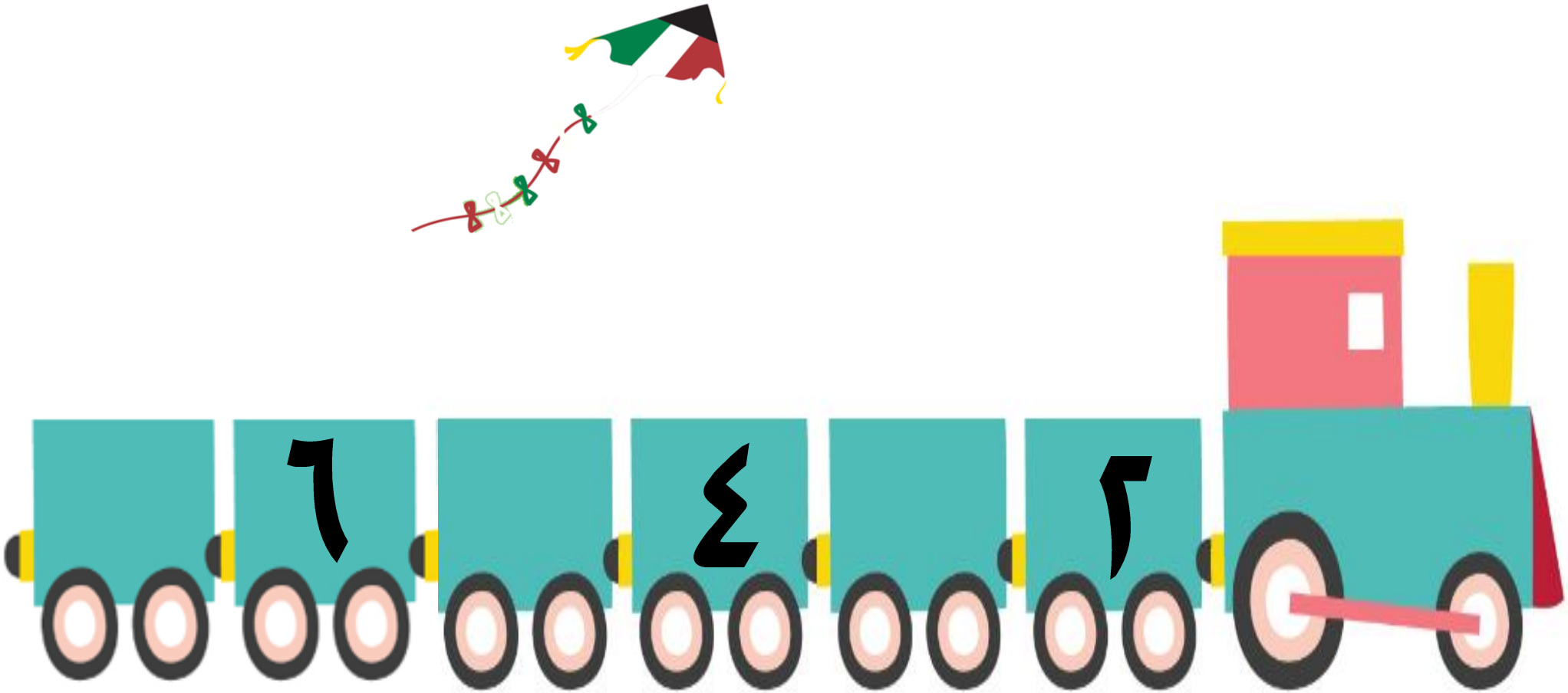

لون المكعبات لإيجاد طريقتين لتكوين العدد ٧.استخدم لونين

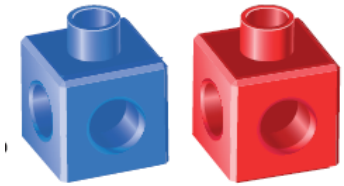

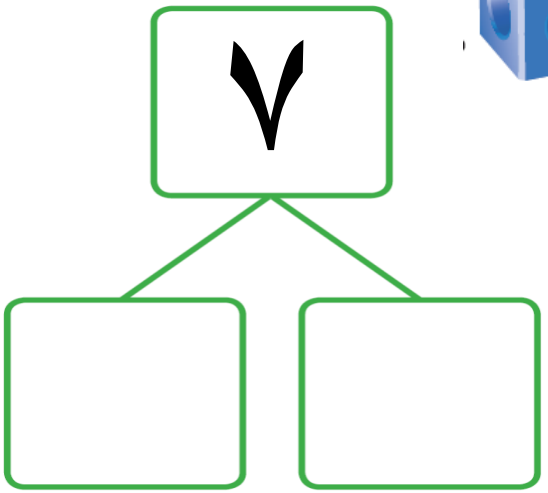

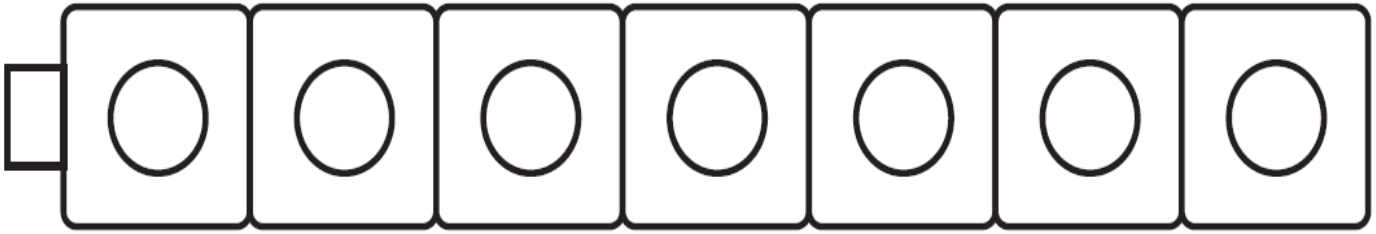

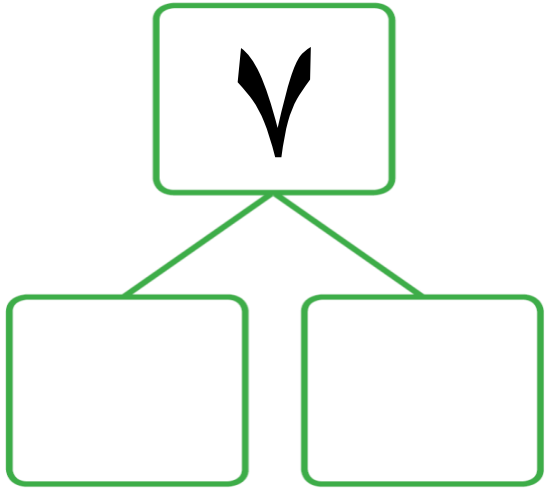

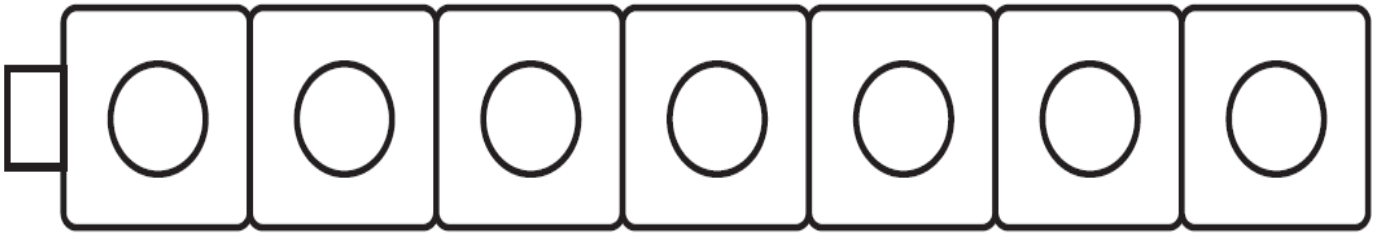

العدد ٨

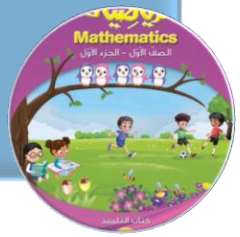

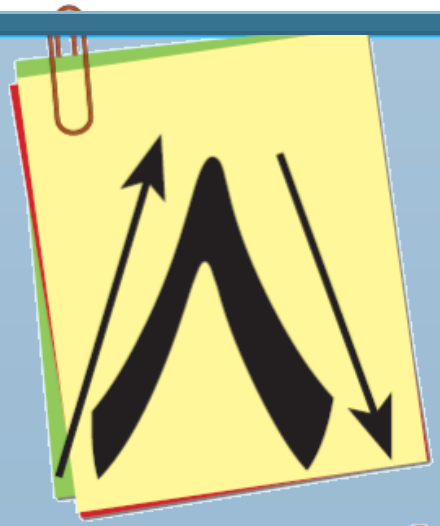

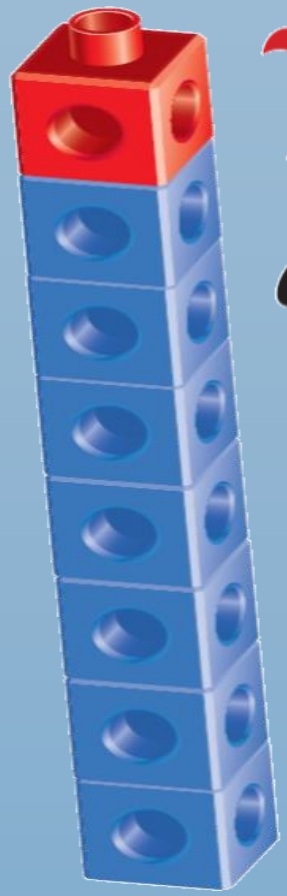

بند (٣-٤)

ثَمانِيَةٌ

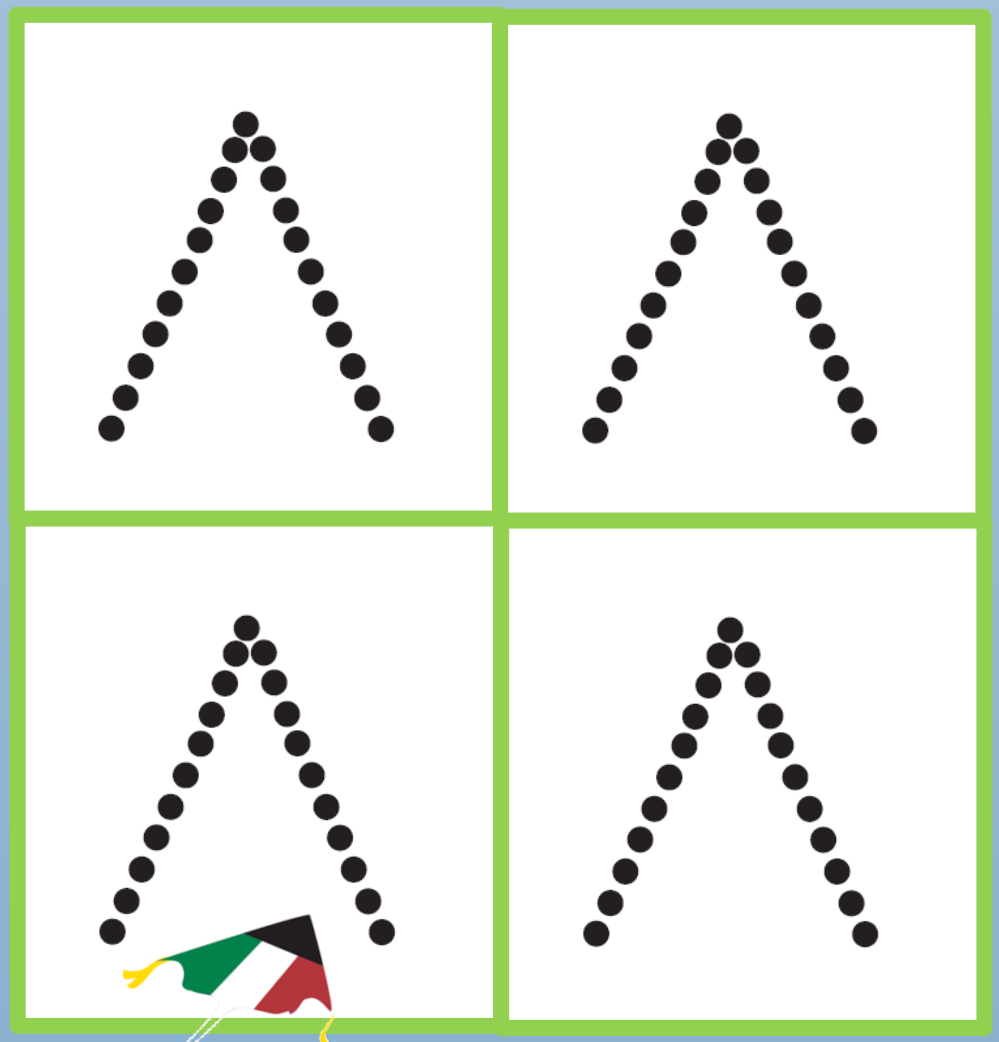

أكمل

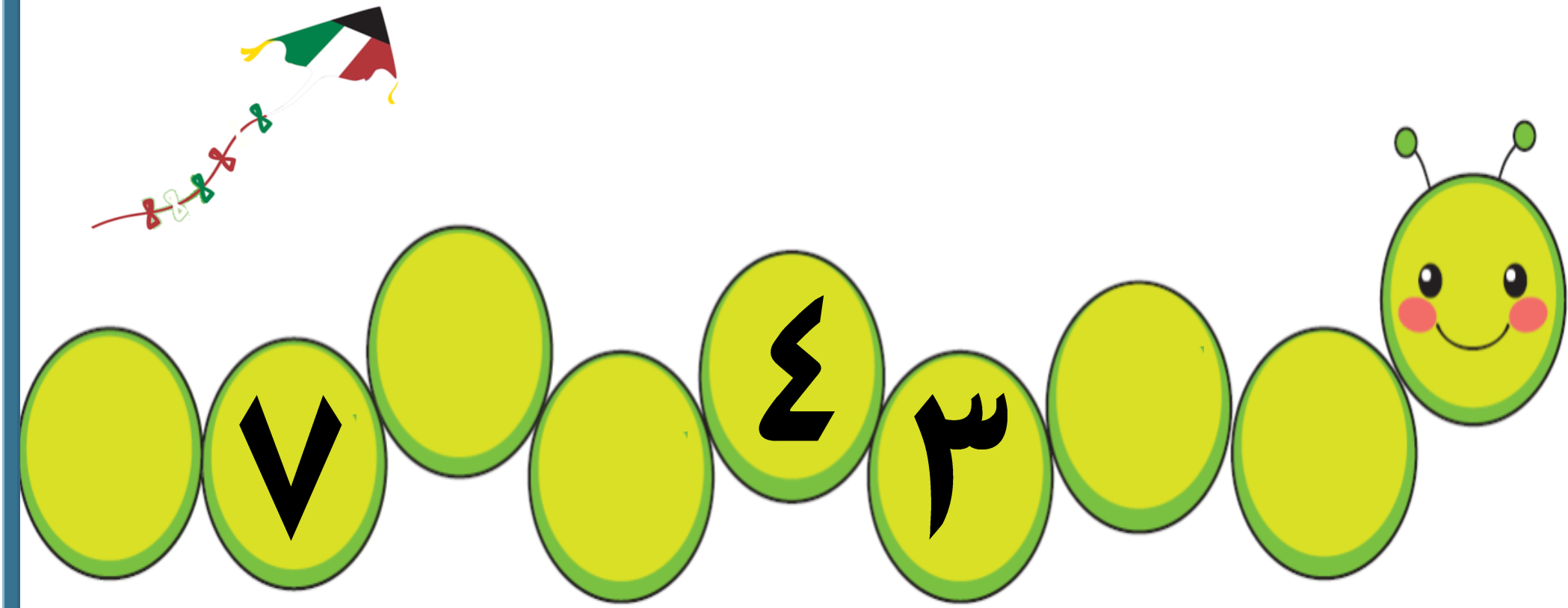

استخدم ● ● لإيجاد طرق مختلفة لتكوين العدد ٨ :

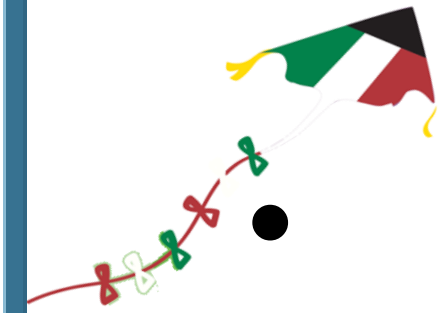

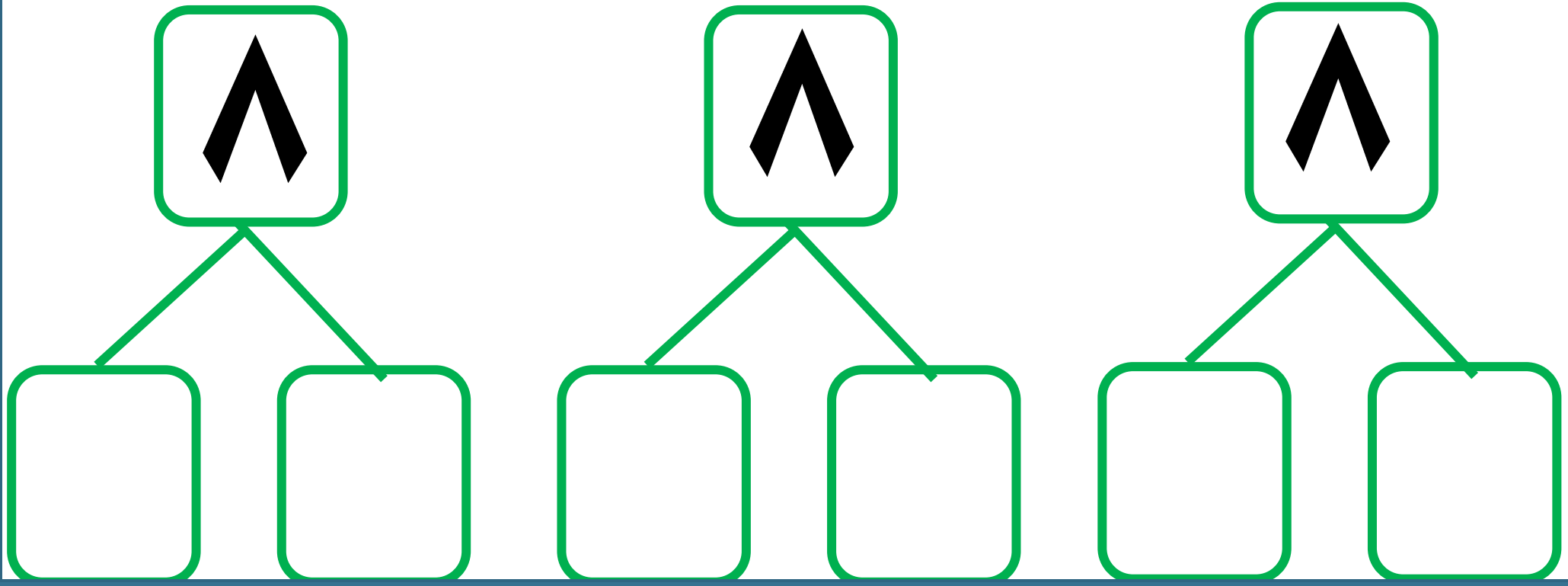

قارن . اكتب رمز العلاقة المناسب < أو > أو =

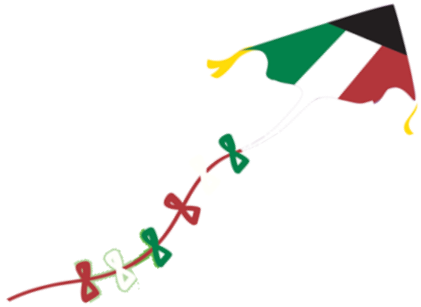

٨ ◯ ٦

٨ ◯ ٨

٢ ◯ ٨

العدد ٩

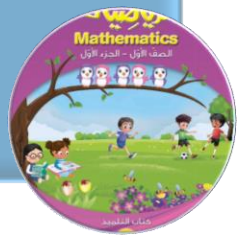

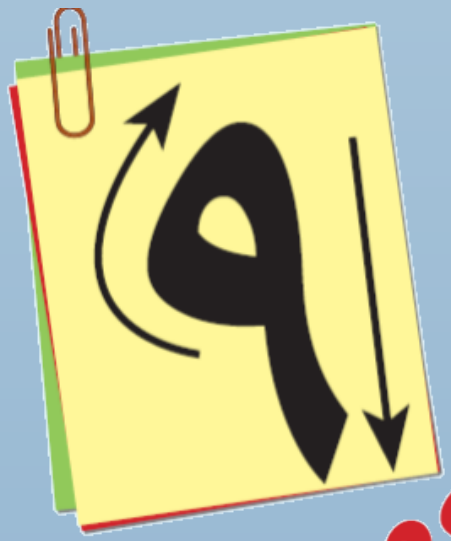

بند (٣-٥)

تِسْعَةٌ

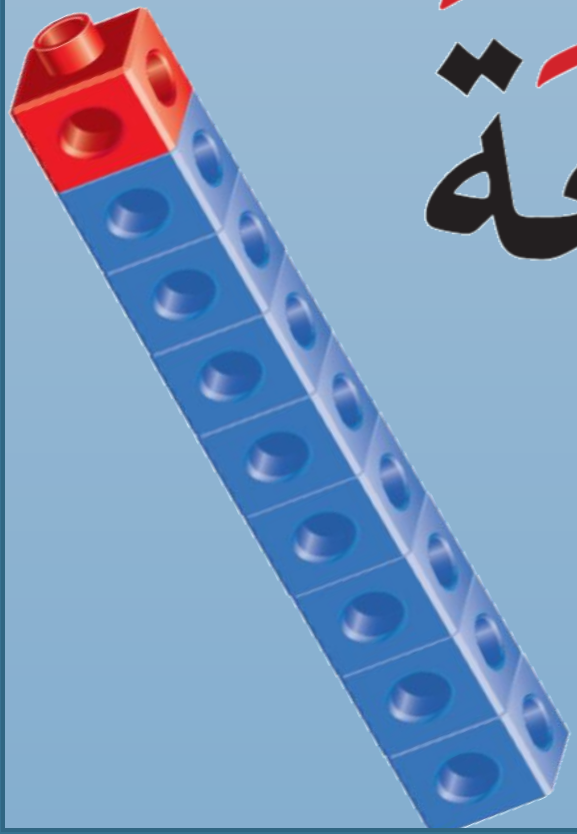

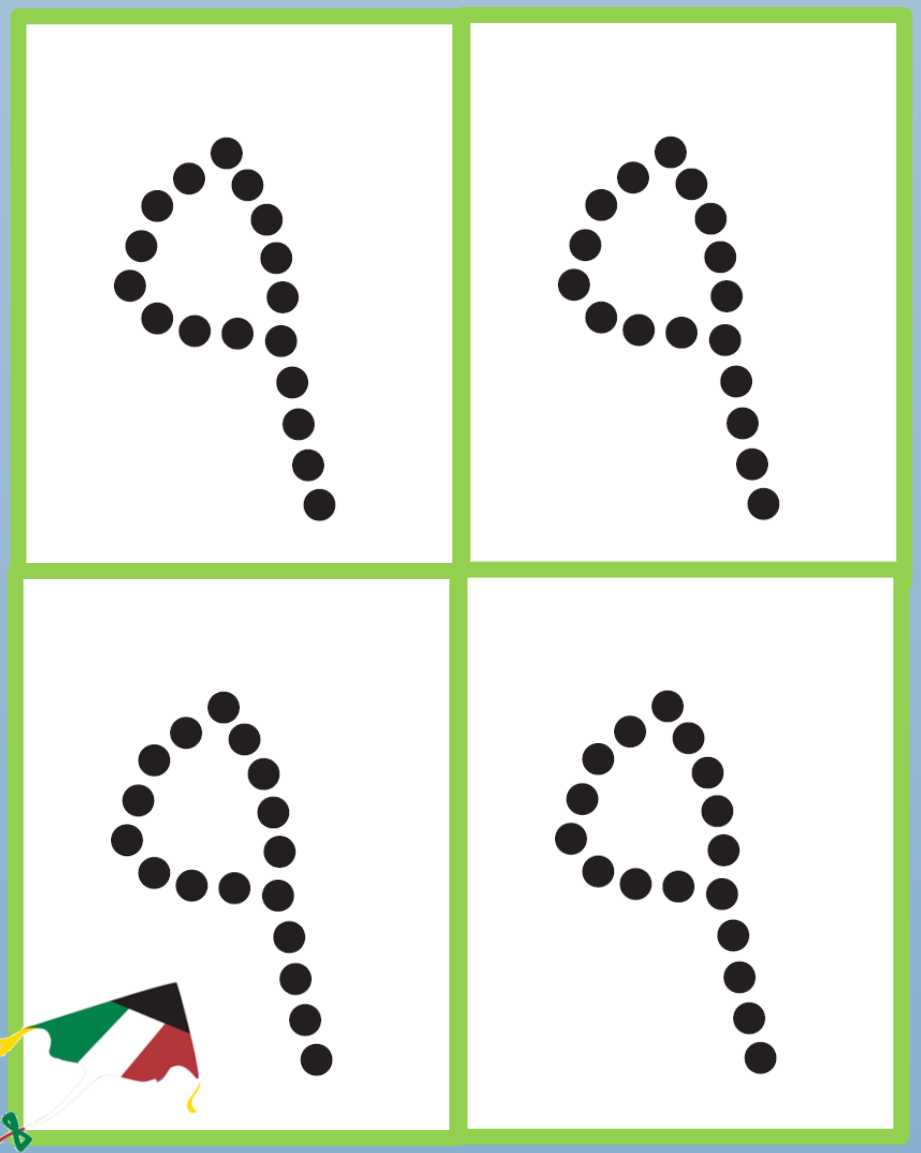

أكمل □

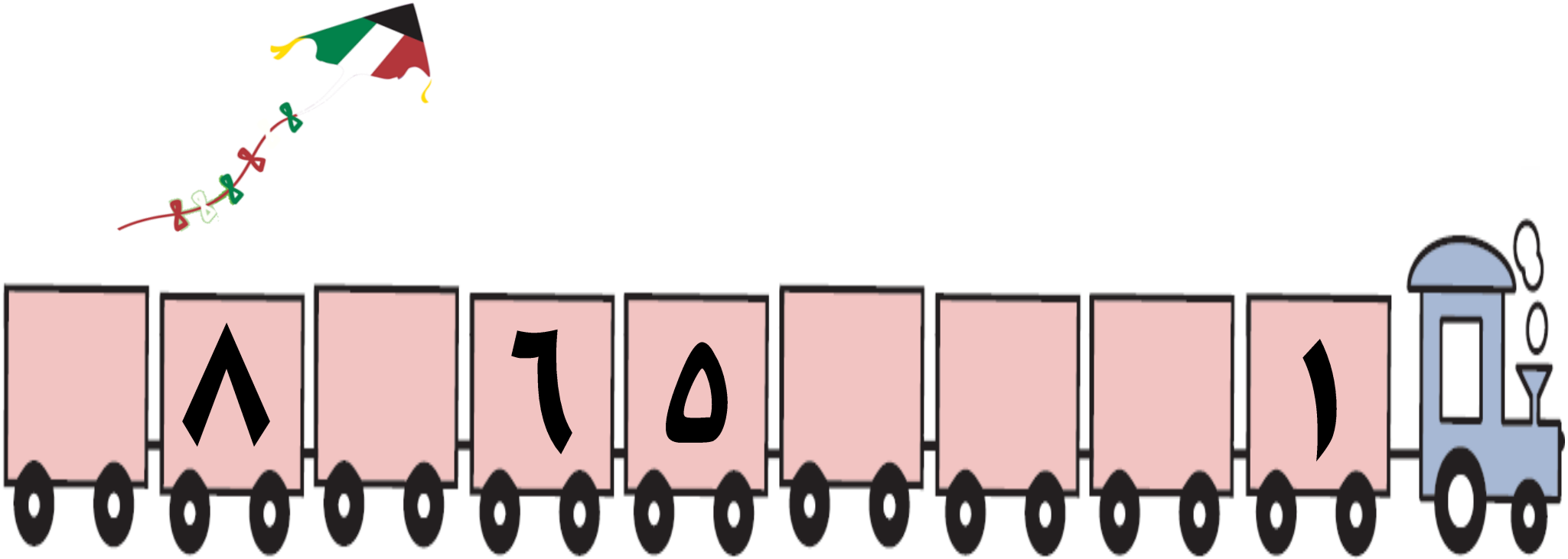

استكمل رسم العناصر بحسب العدد الموضح رمزه

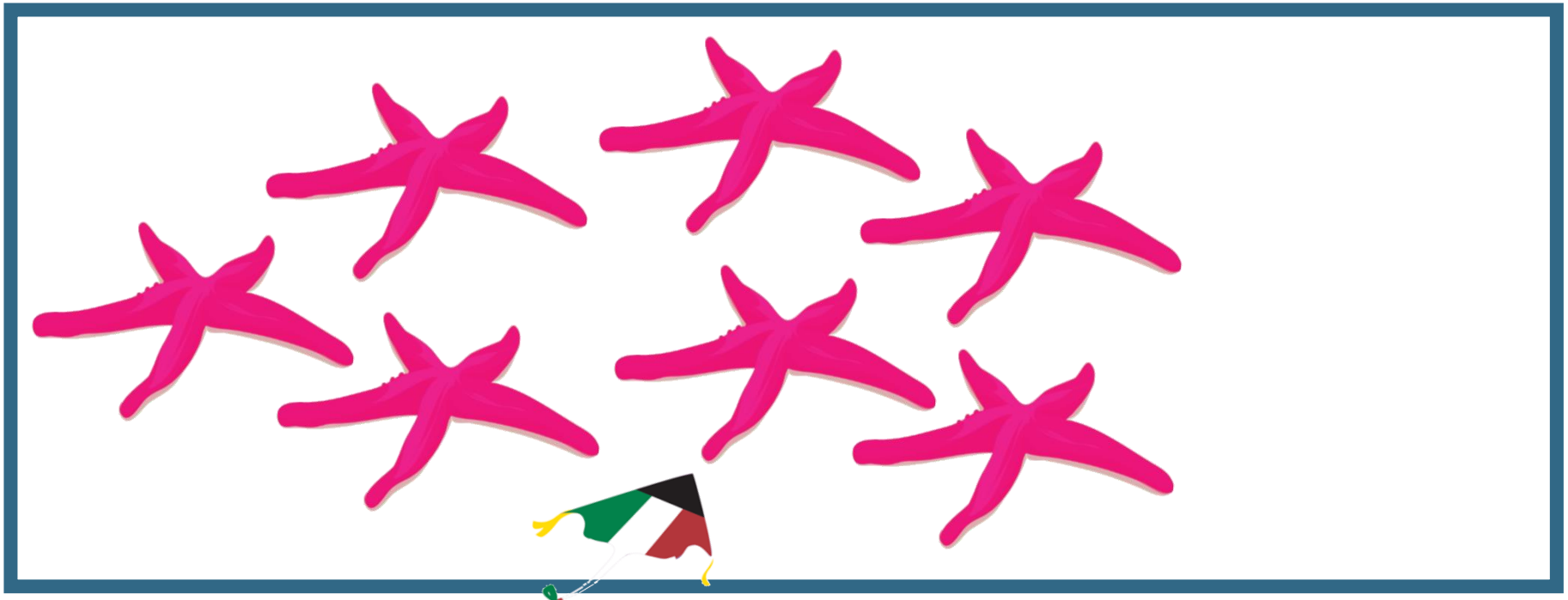

٩

استكمل رسم العناصر بحسب العدد الموضح رمزه

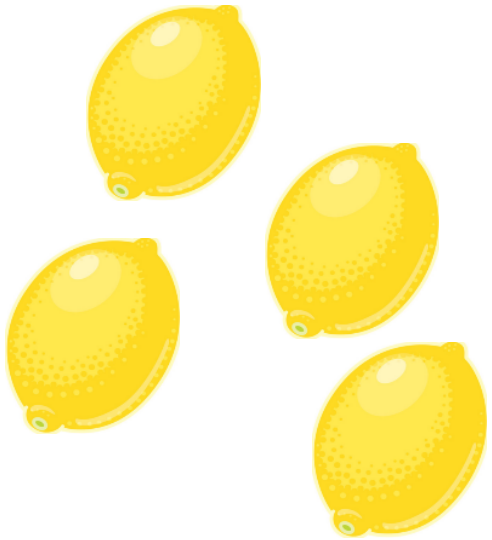

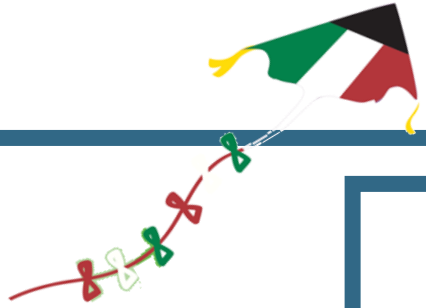

٩

أيهما أكبر: ٩ أم ٦؟ وضح إجابتك بالرسم

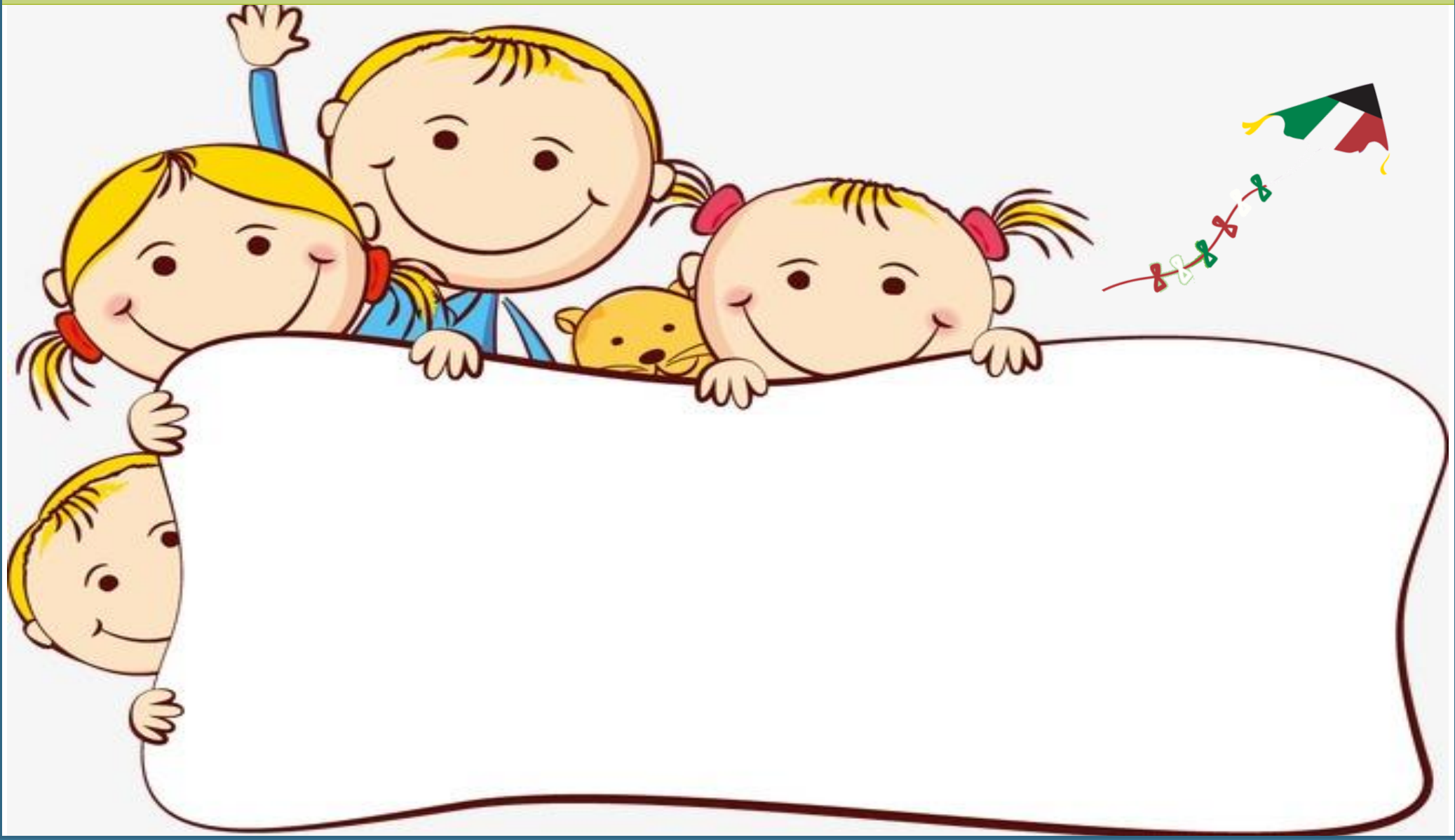

العدد صفر

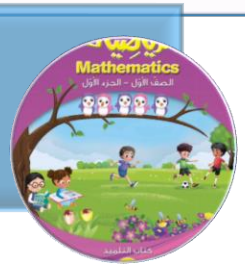

بند (٣-٦)

أكمل. حدد موقع العدد صفر على خط الأعداد

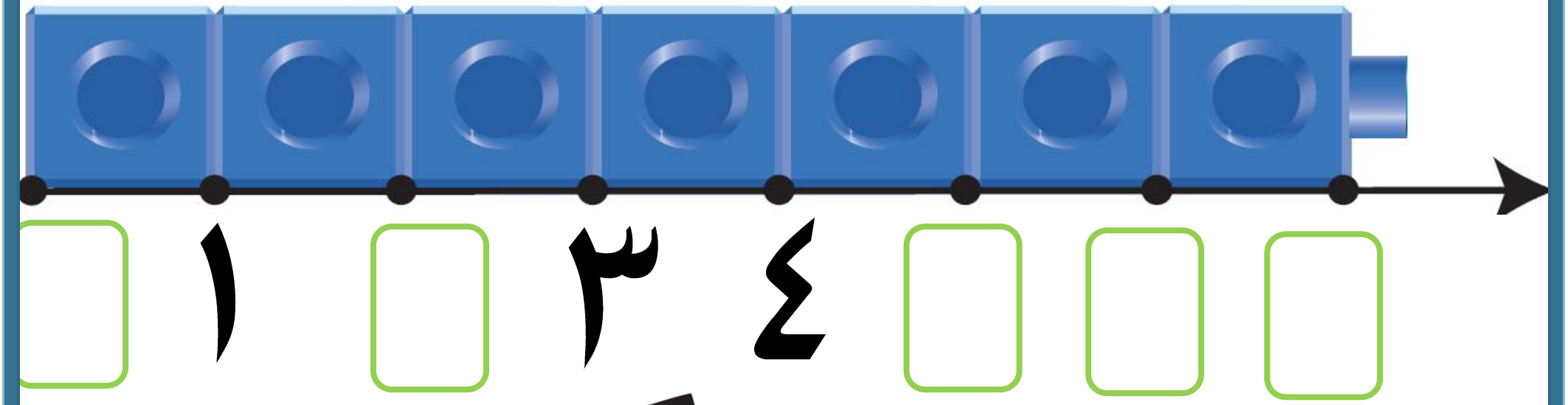

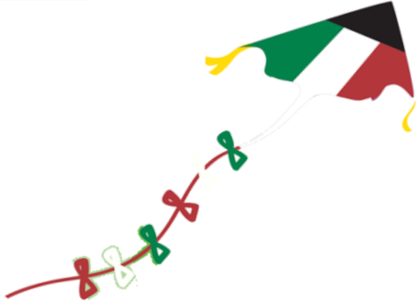

اكتب عدد 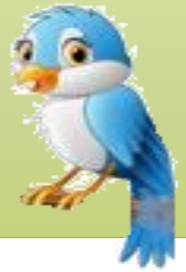 احك قصة رياضية عما تشاهده

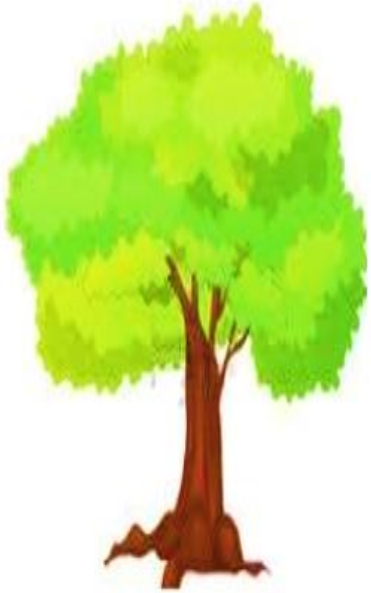

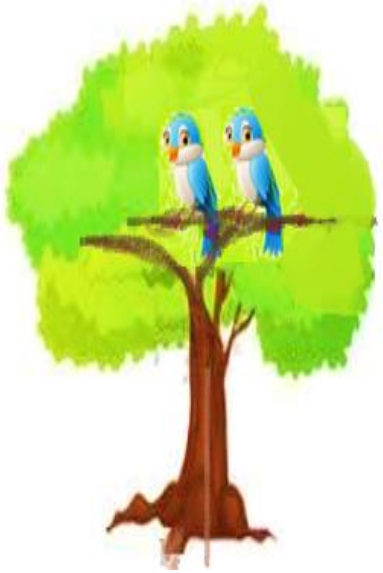

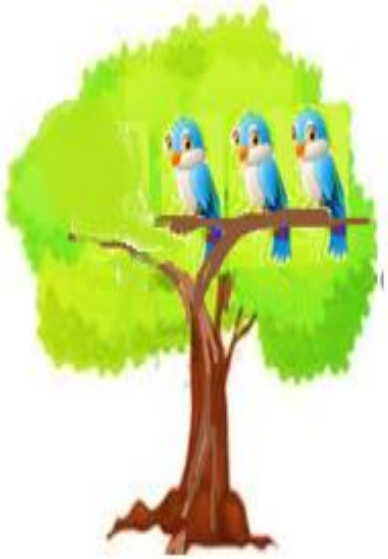

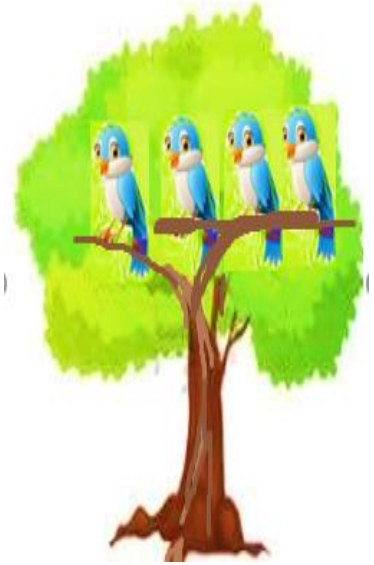

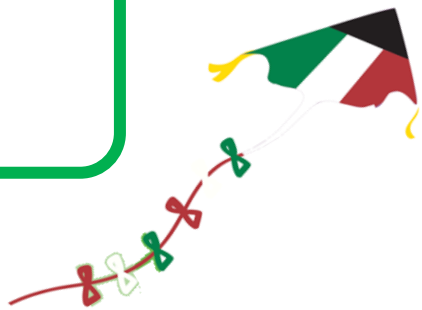

قارن . اكتب رمز العلاقة المناسب < أو > أو =

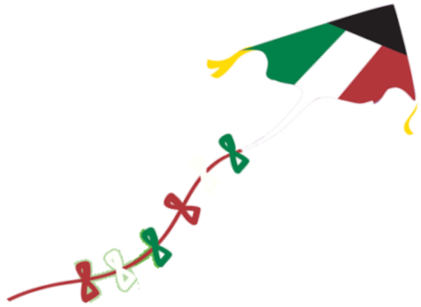

٠ ○ ١

٧ ○ ٠

٠ ○ ٦

العدد ١٠

بند (٣-٧)

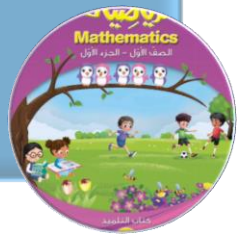

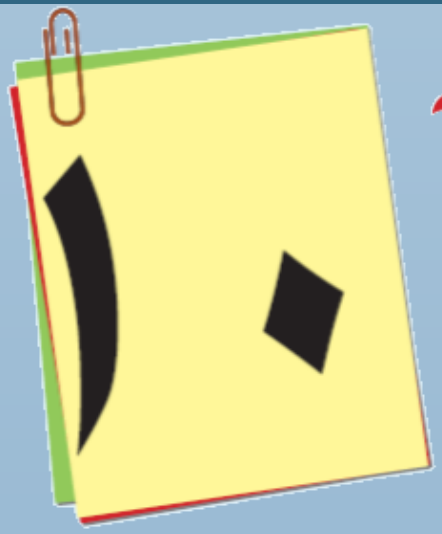

عَشَرَةٌ

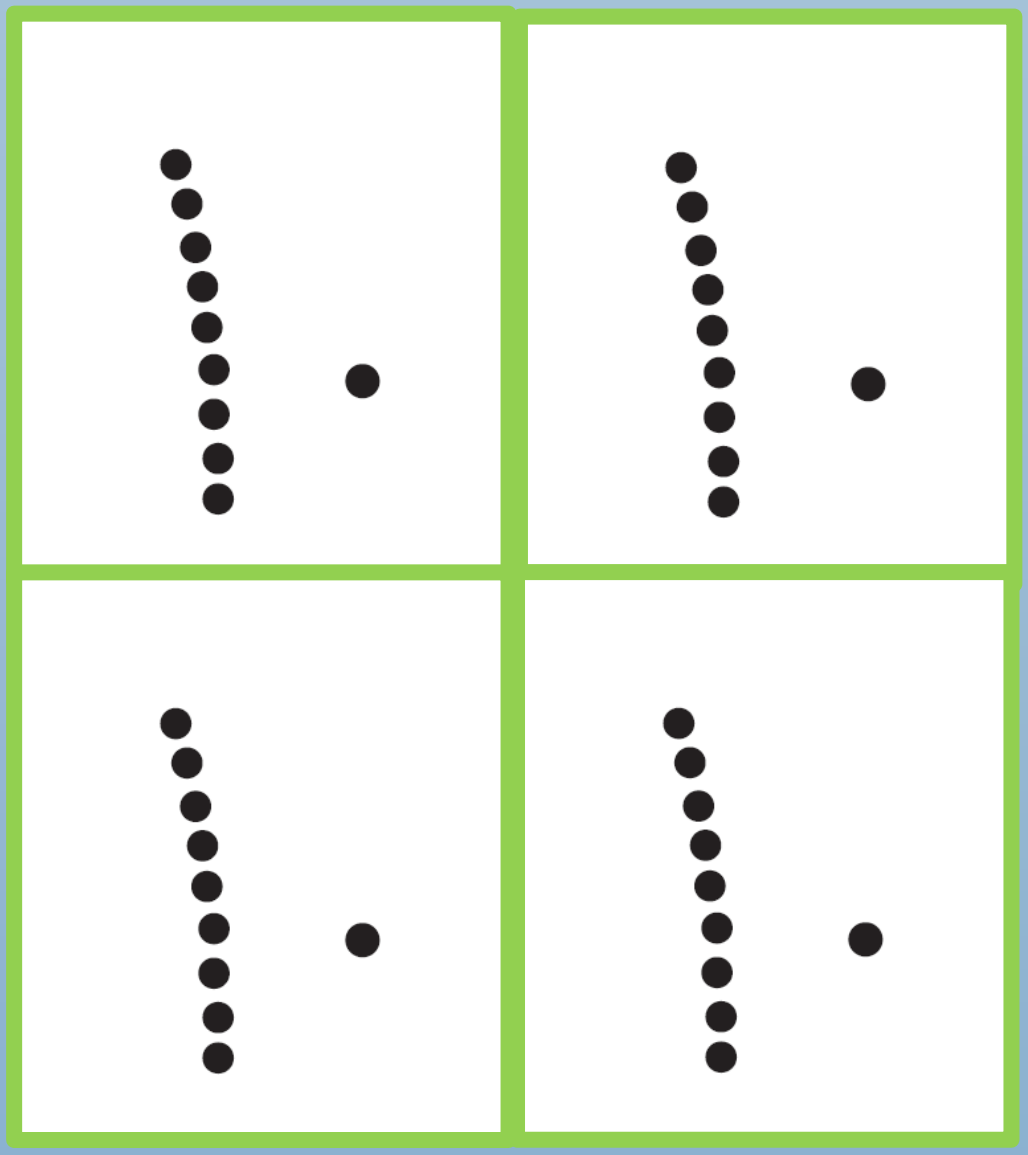

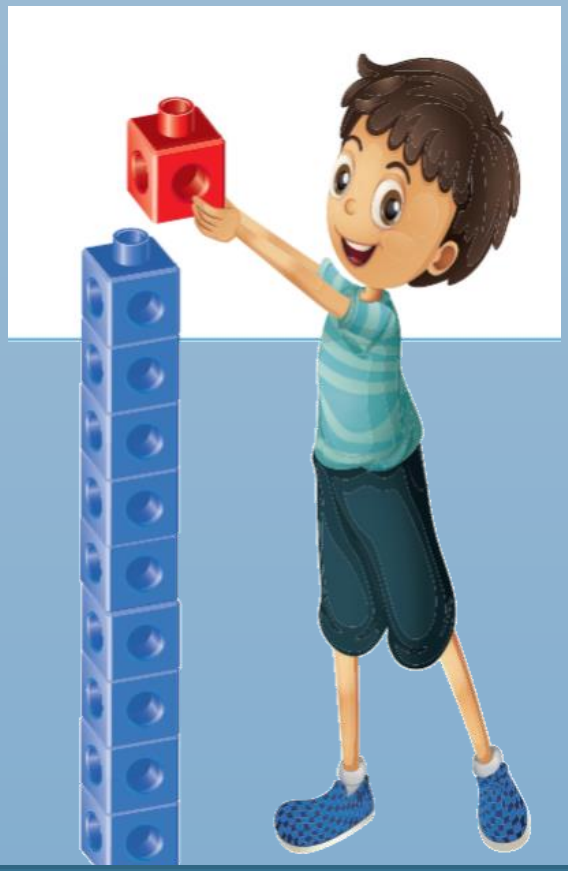

أكمل. حدد موقع العدد ١٠ على خط الأعداد

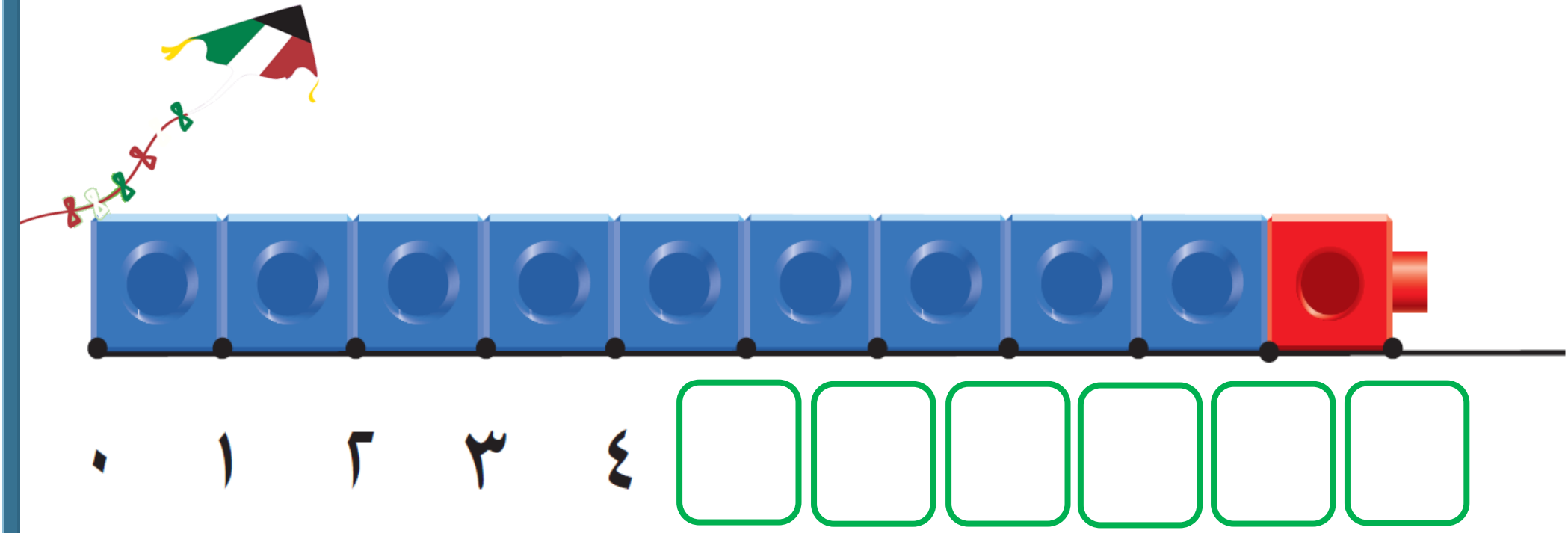

اكتب رمز العدد الممثل

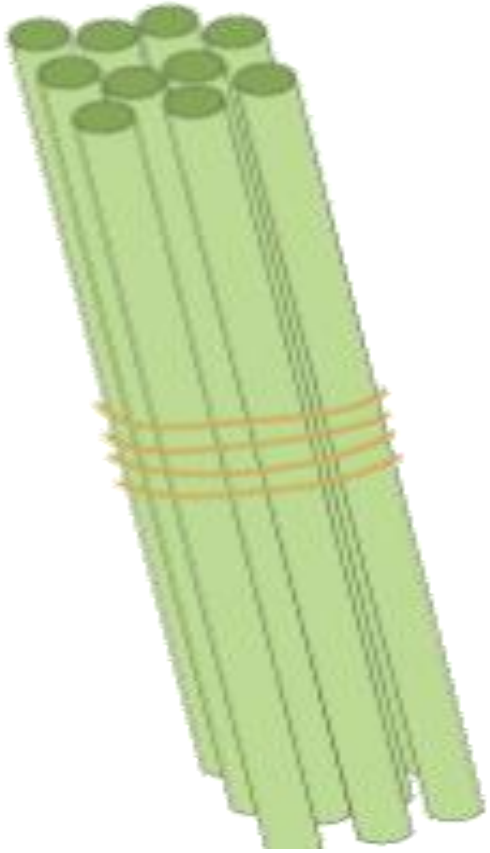

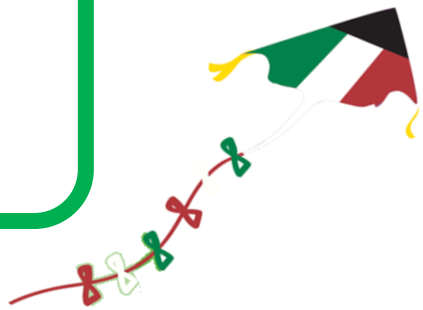

اكتب رمز العدد الممثل

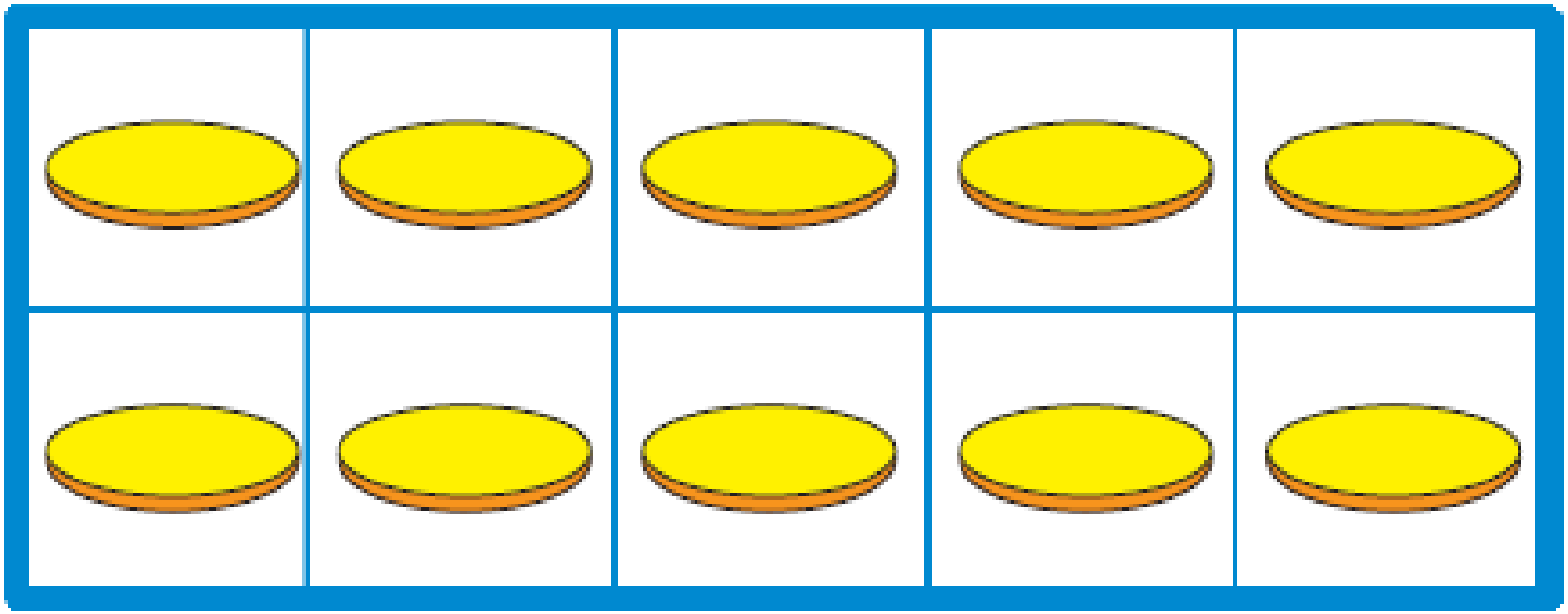

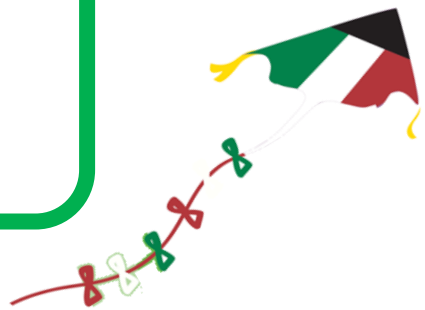

اكتب رمز العدد الممثل

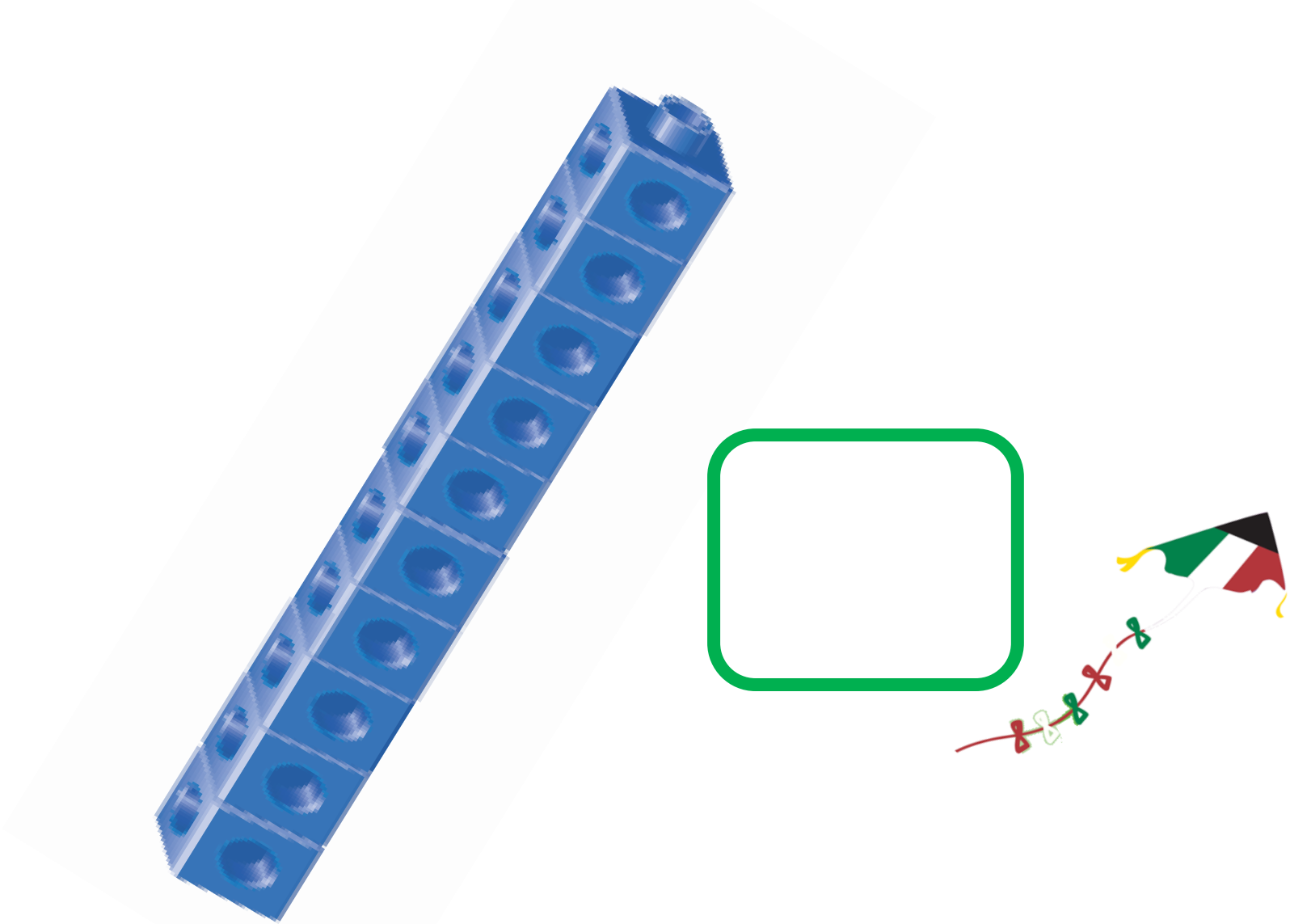

استخدم ● ● لإيجاد طرق مختلفة لتكوين العدد ١٠

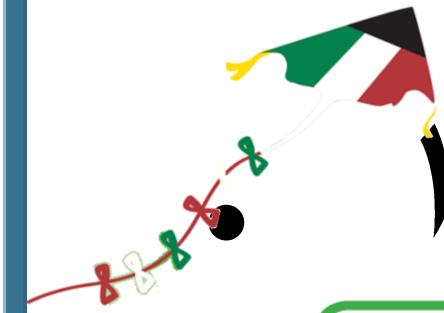

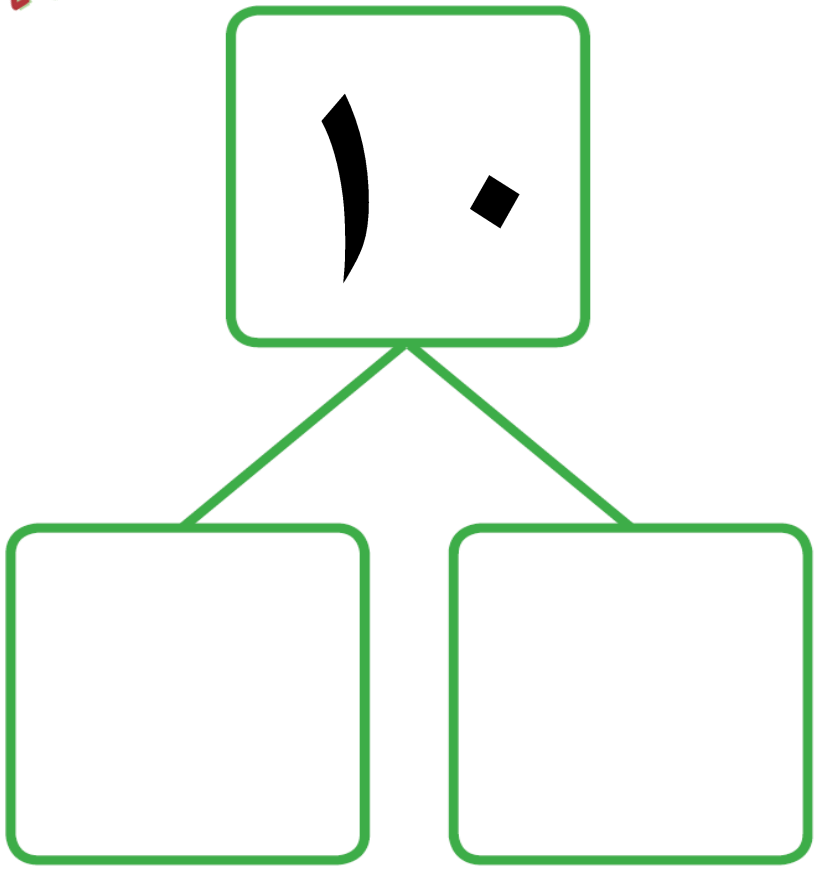

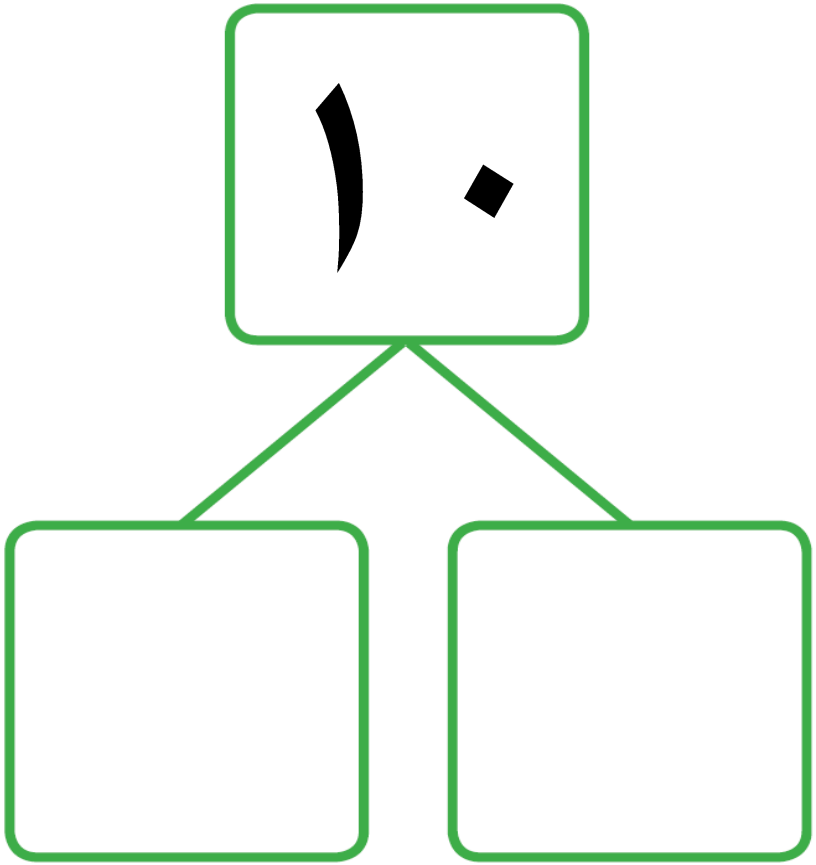

العدد ١١

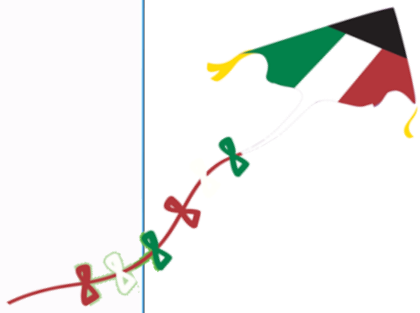

بند (٣-٨)

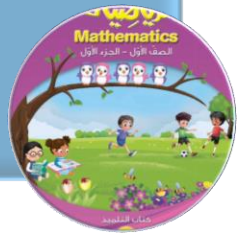

١١

أَحَدَ عَشَرَ

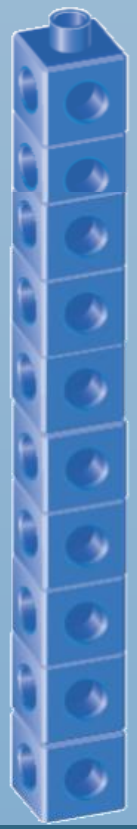

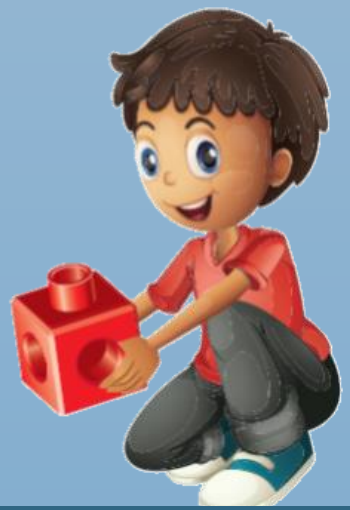

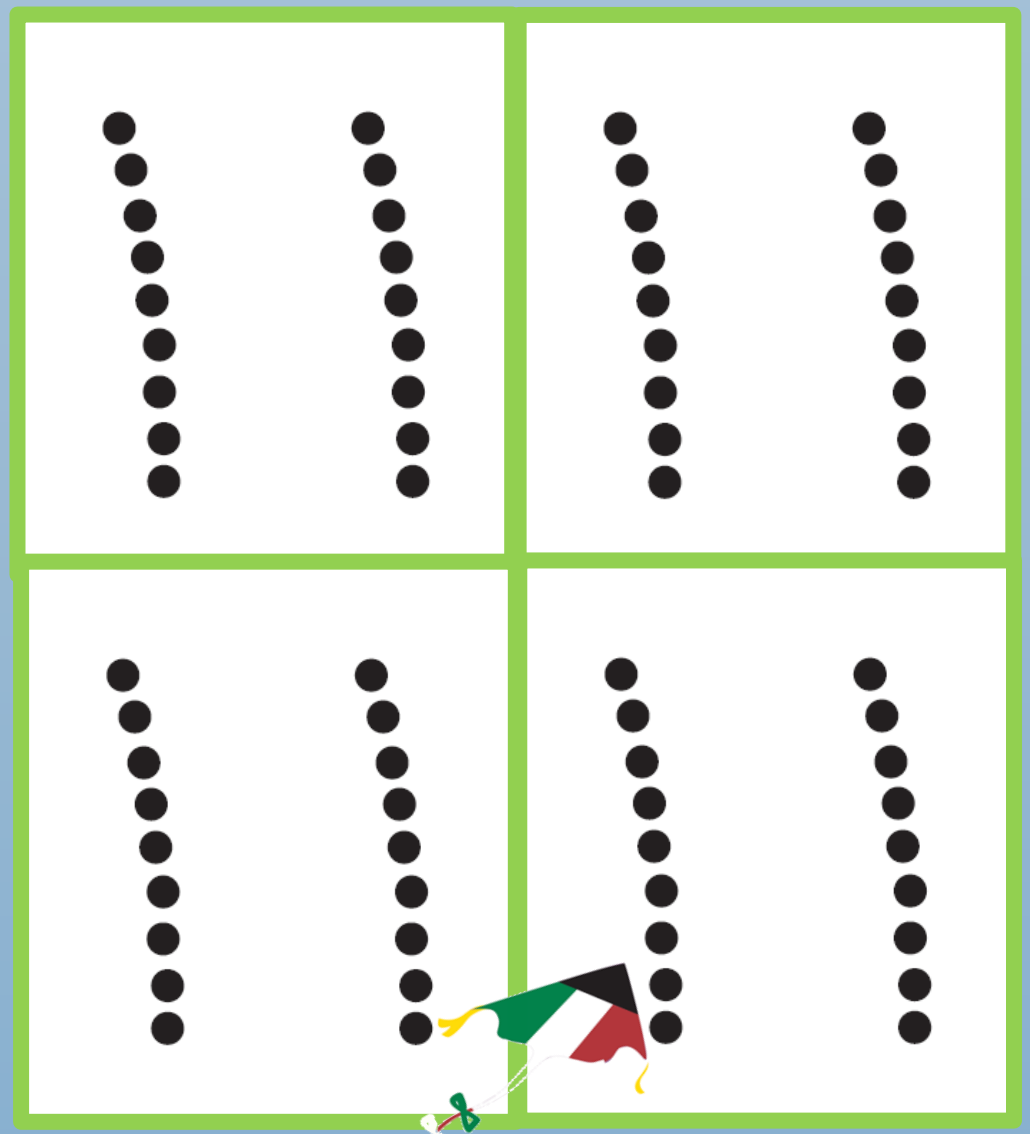

أكمل. حدد موقع العدد ١١ على خط الأعداد

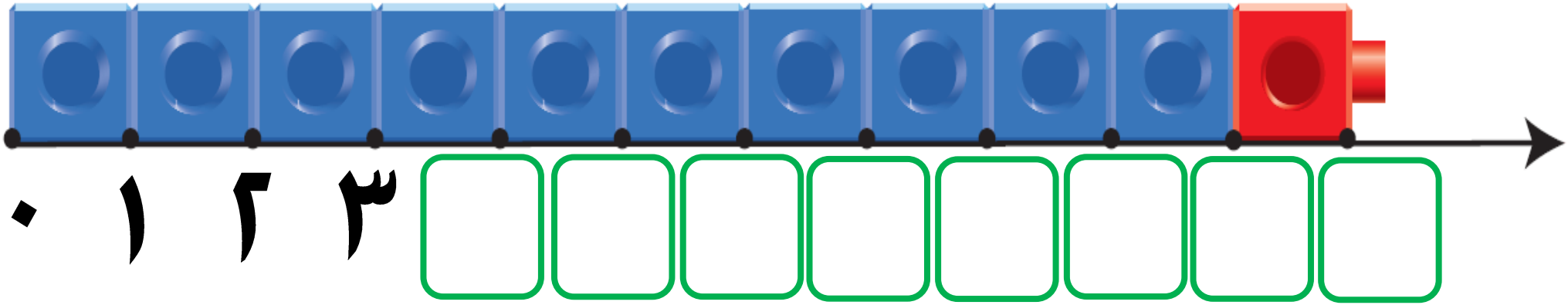

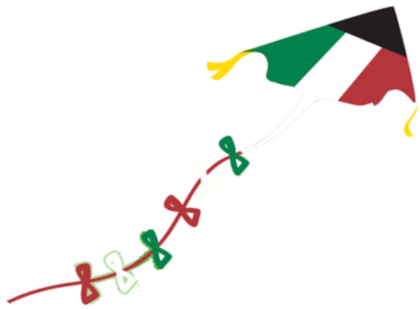

اكتب رمز العدد الممثل

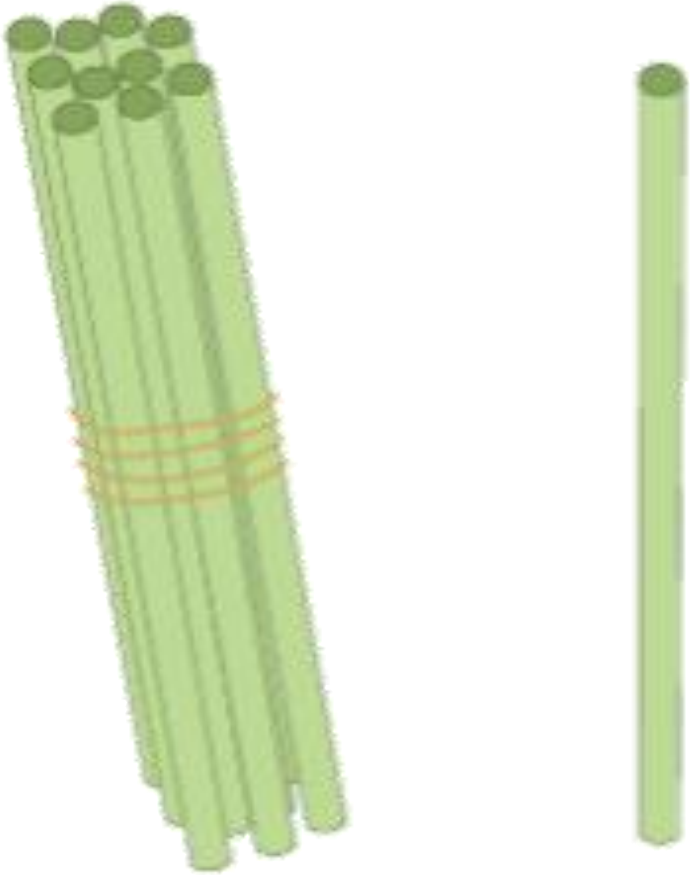

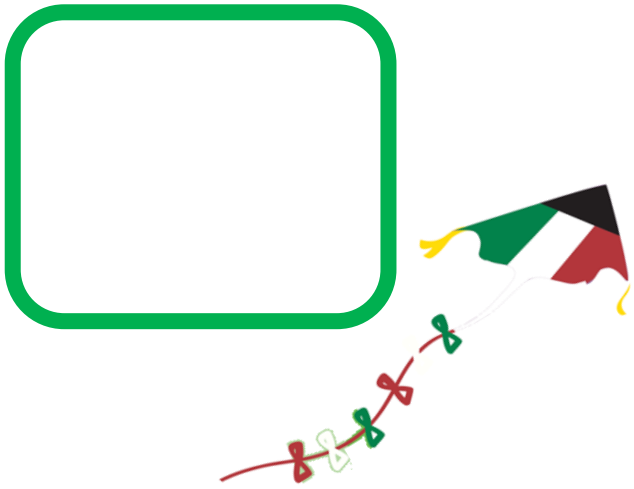

اكتب رمز العدد الممثل

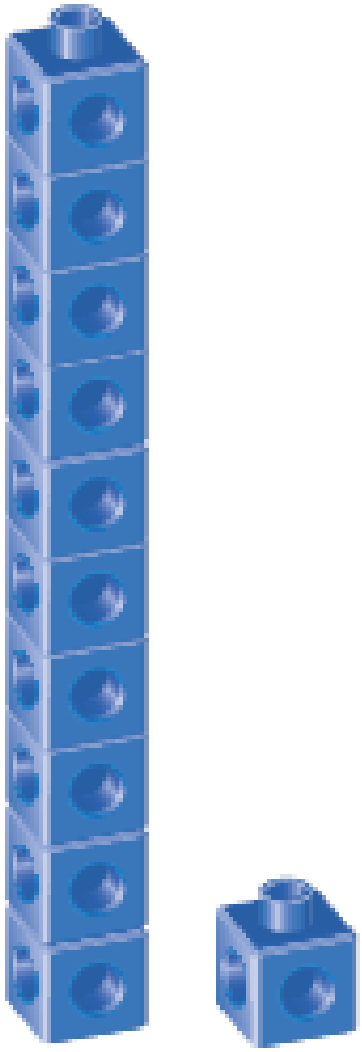

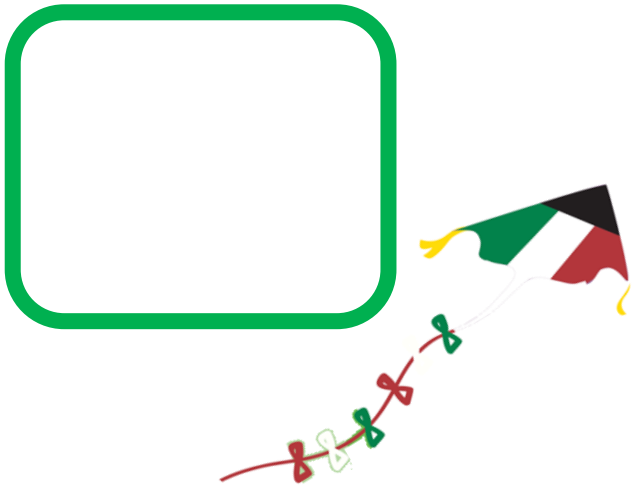

اكتب رمز العدد الممثل

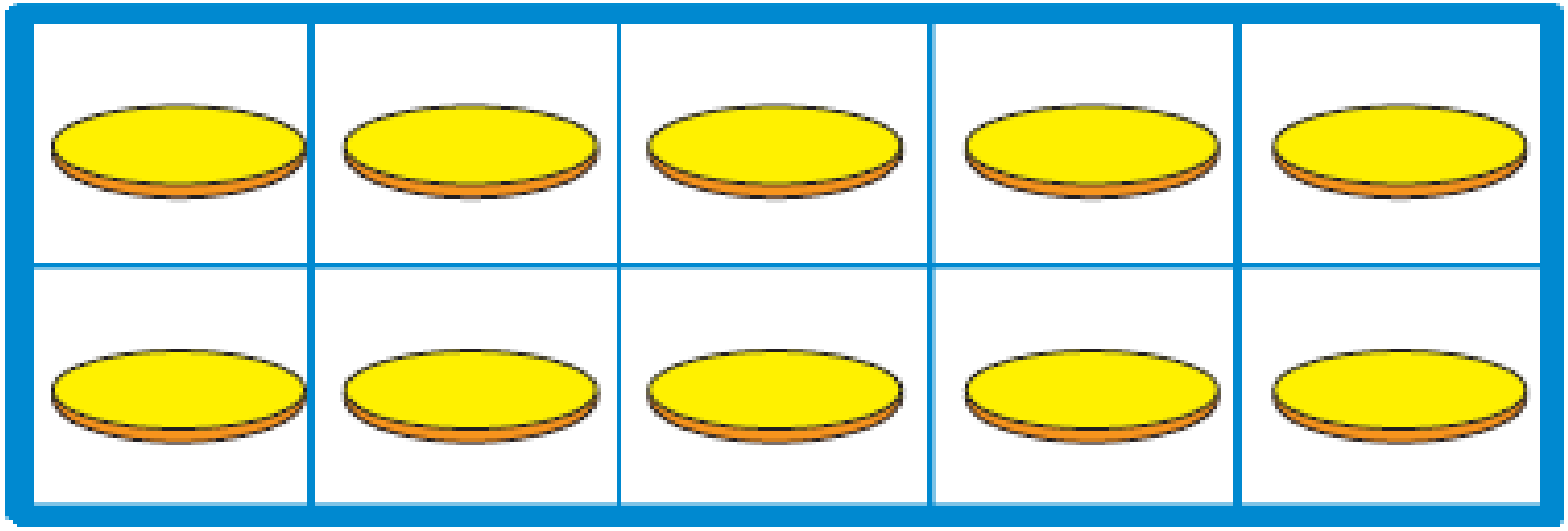

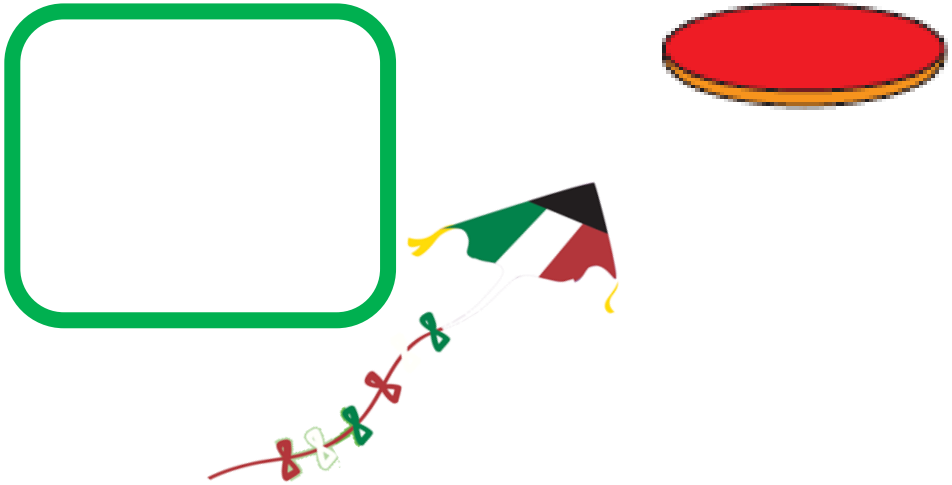

استكمل رسم العناصر بحسب العدد الموضح رمزه

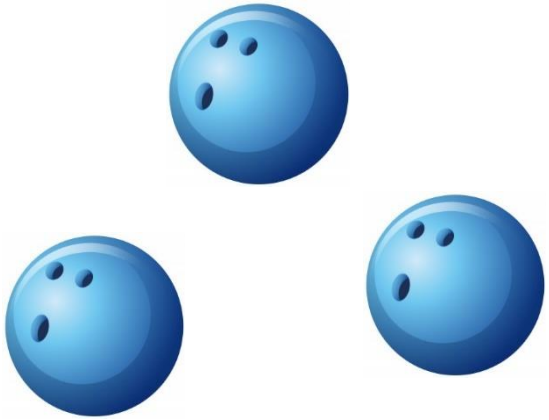

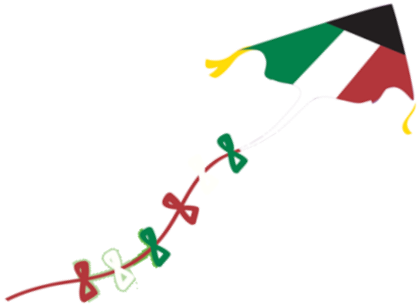

١١

استكمل رسم العناصر بحسب العدد الموضح رمزه

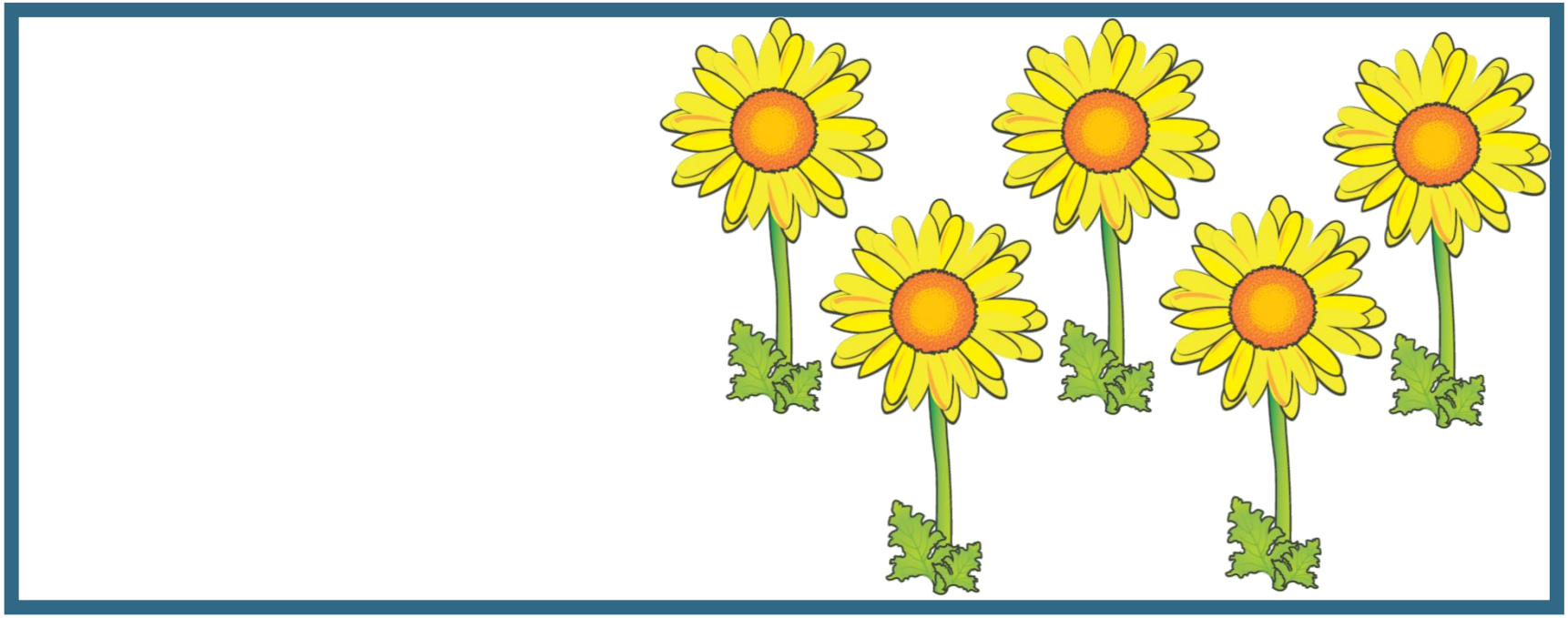

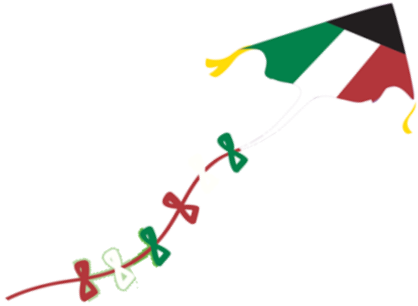

١١

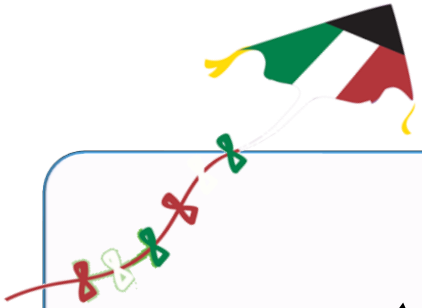

العدد ١٢

بند (٣-٩)

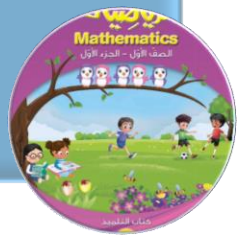

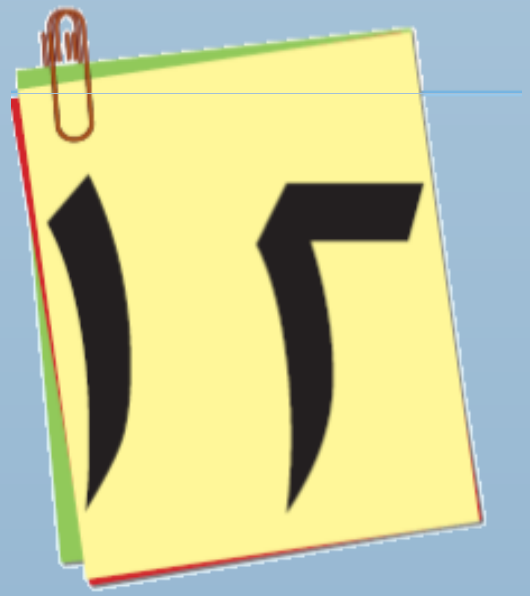

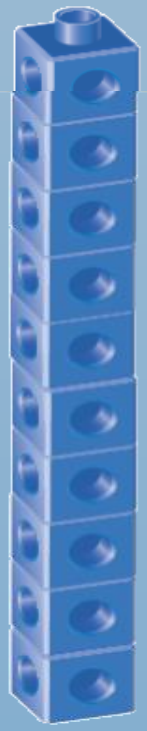

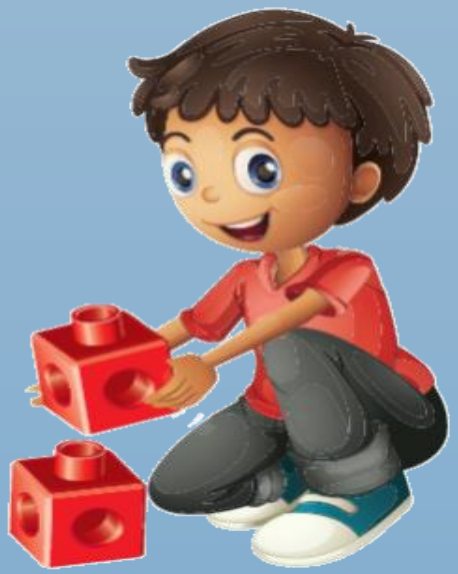

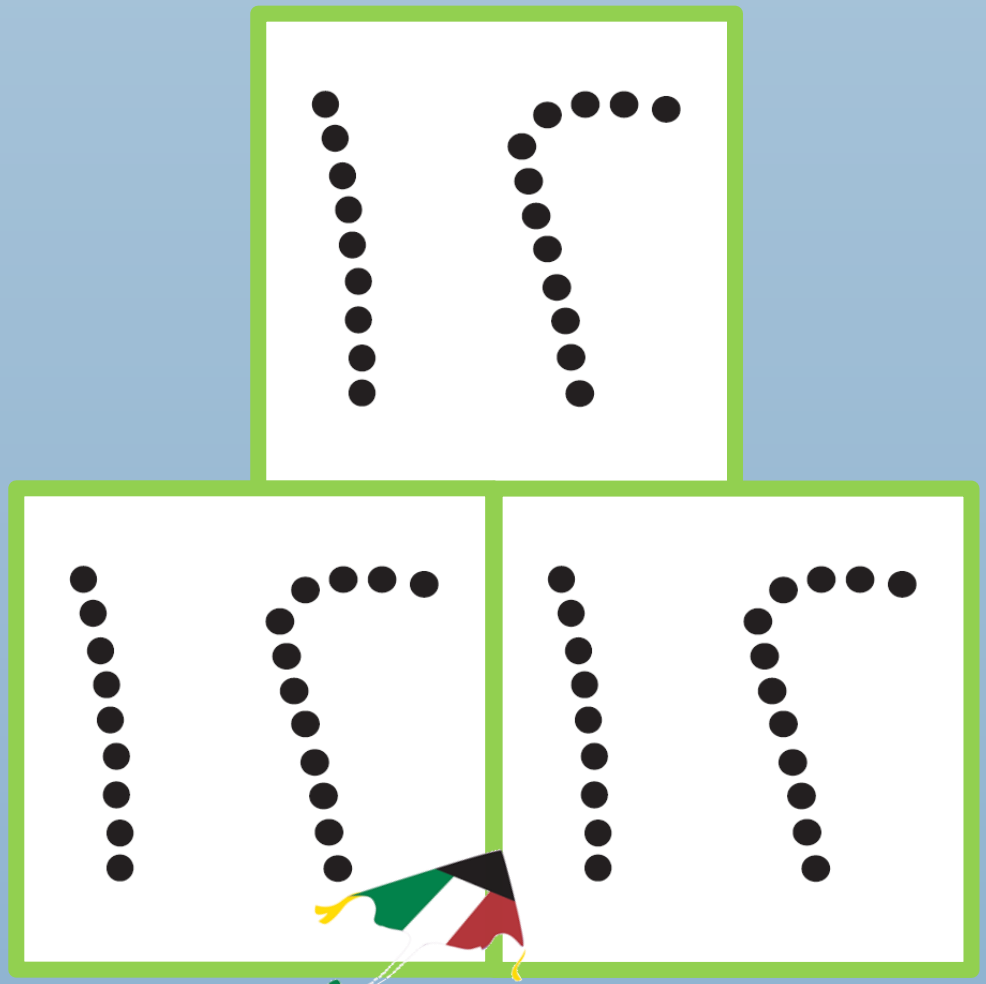

اِثْنا عَشَرَ

أكمل □

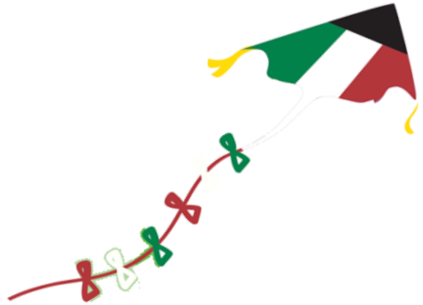

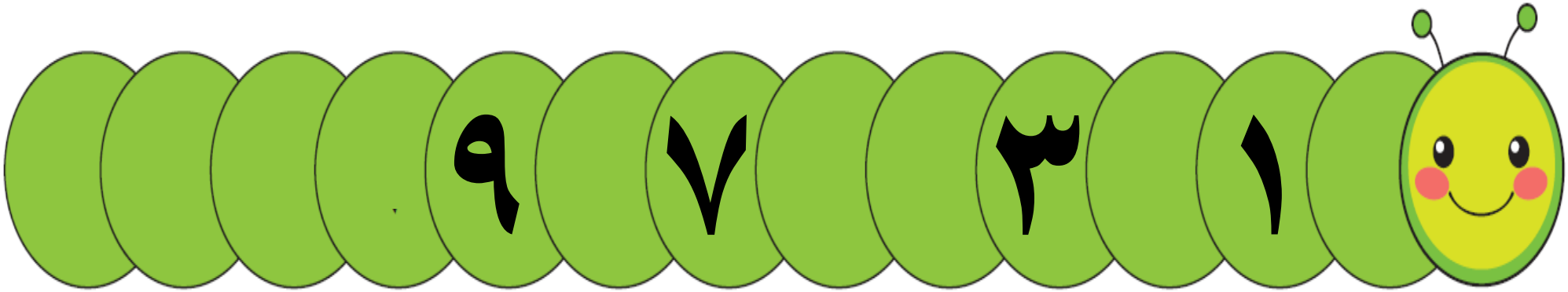

اكتب رمز العدد الممثل

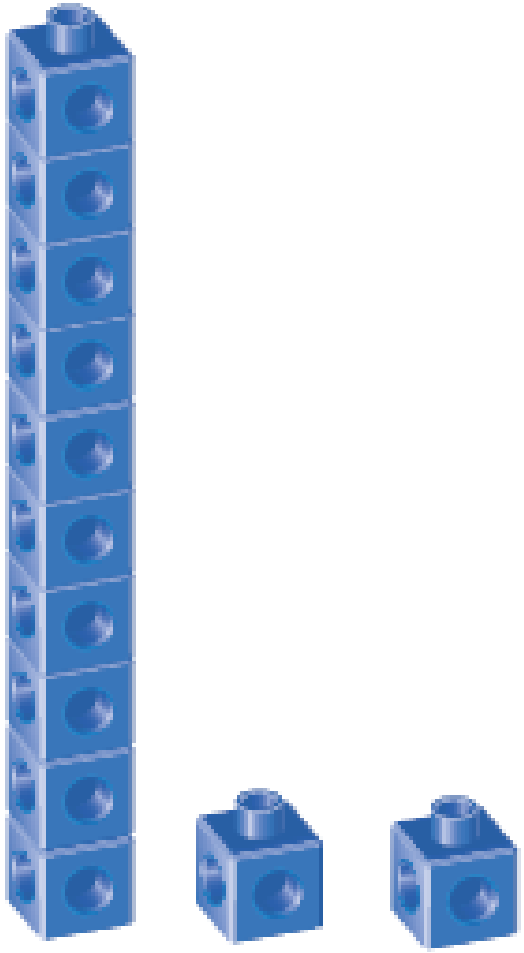

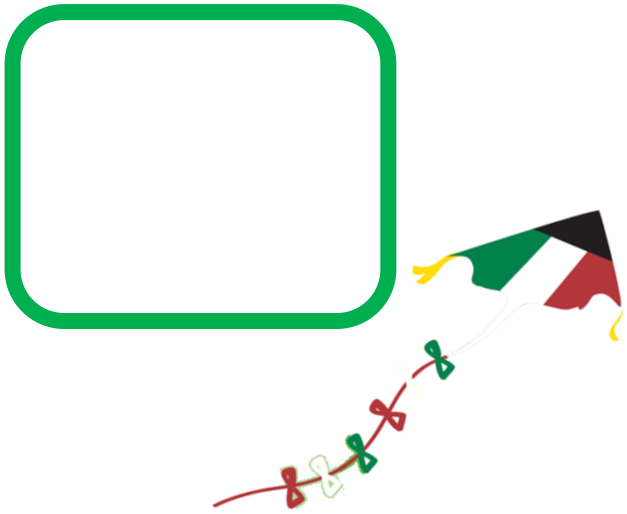

اكتب رمز العدد الممثل

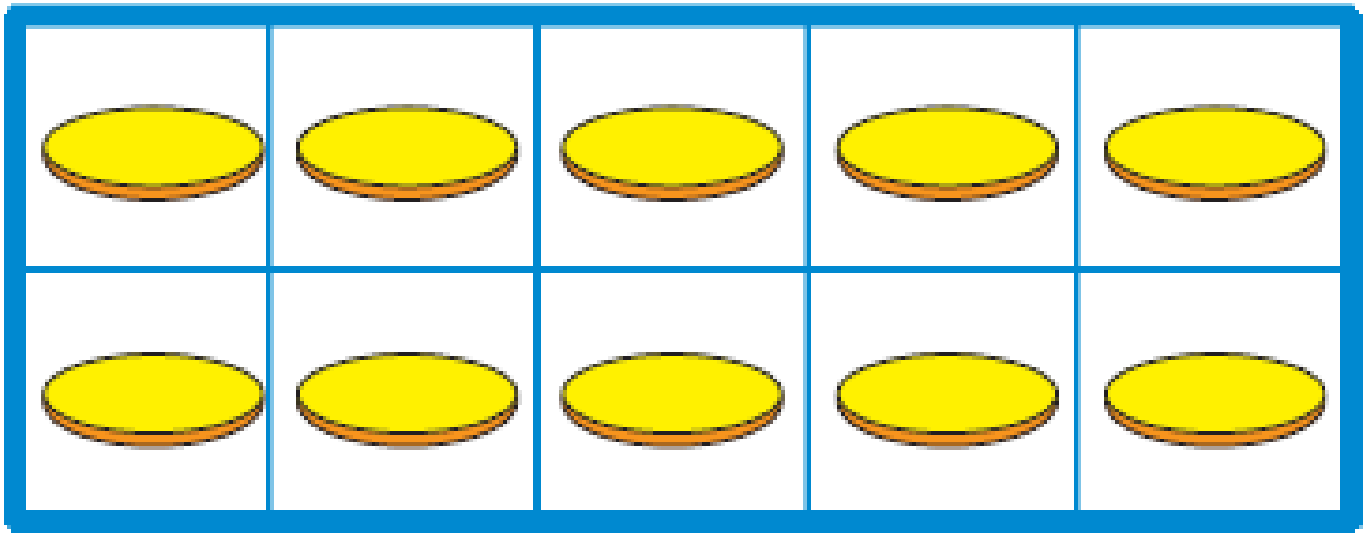

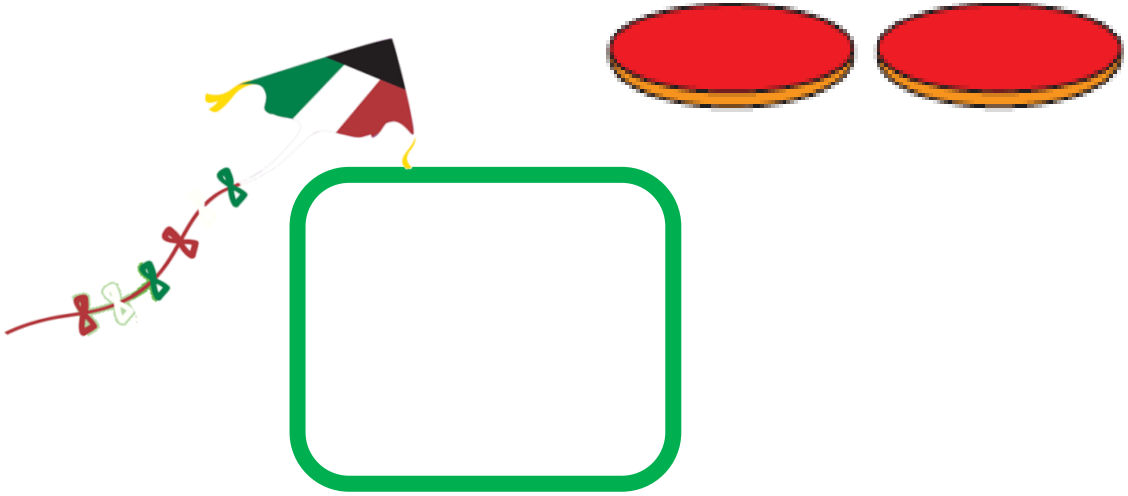

اكتب رمز العدد الممثل

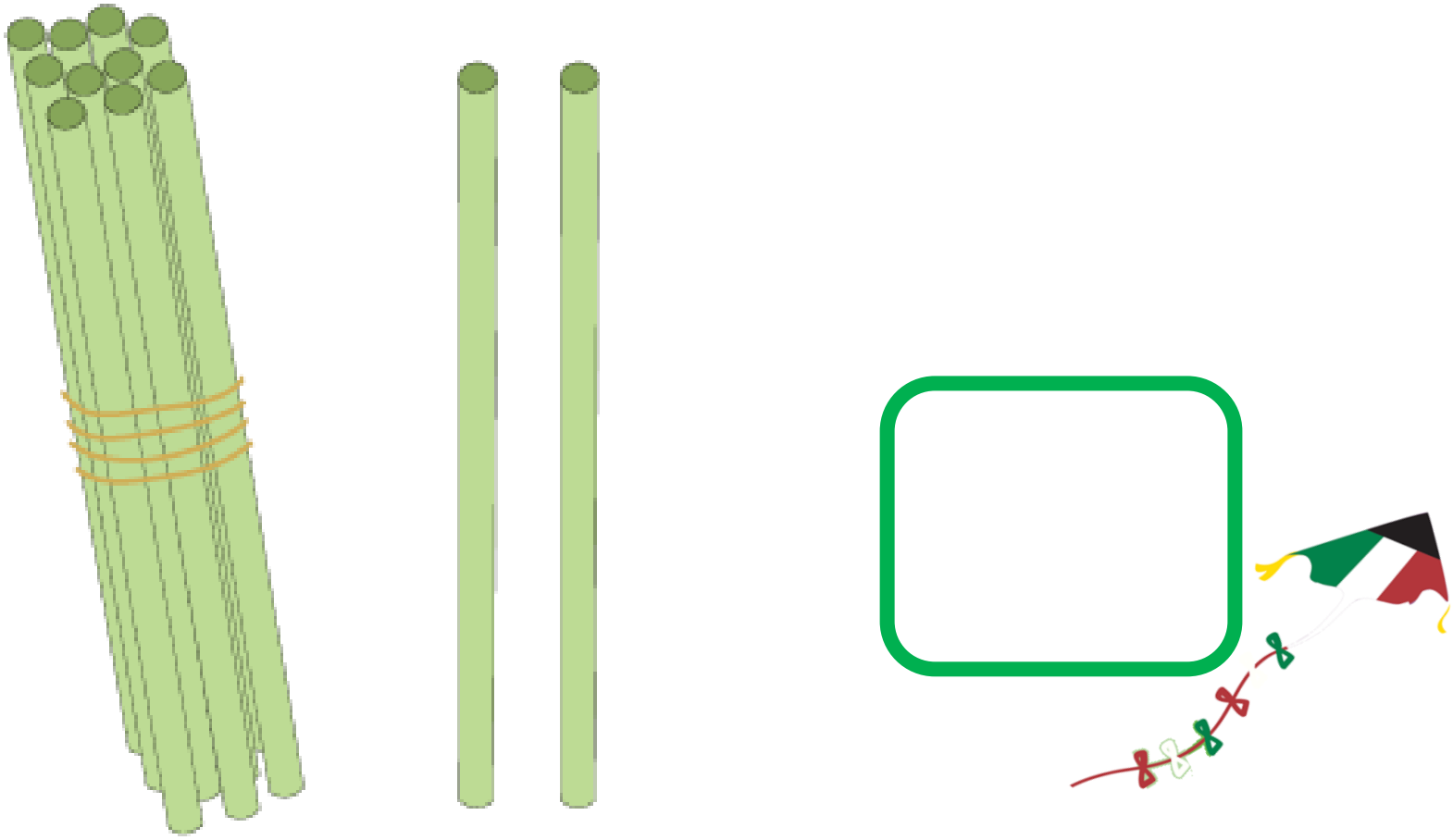

استخدم ● ● لإيجاد طرق مختلفة لتكوين العدد ١٢

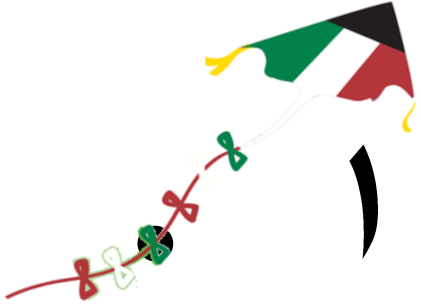

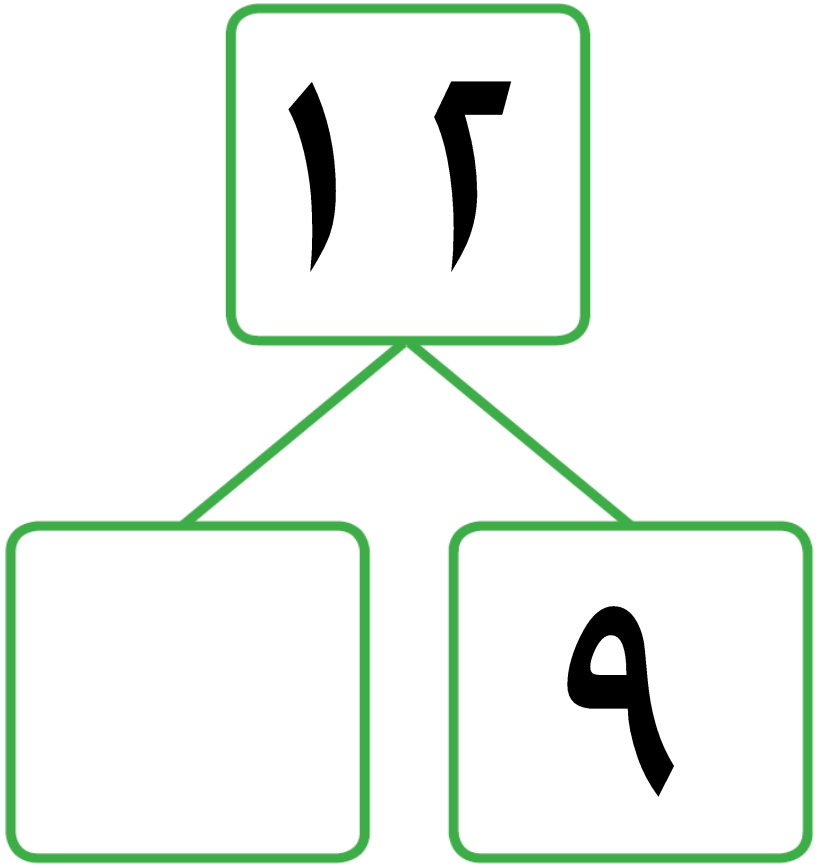

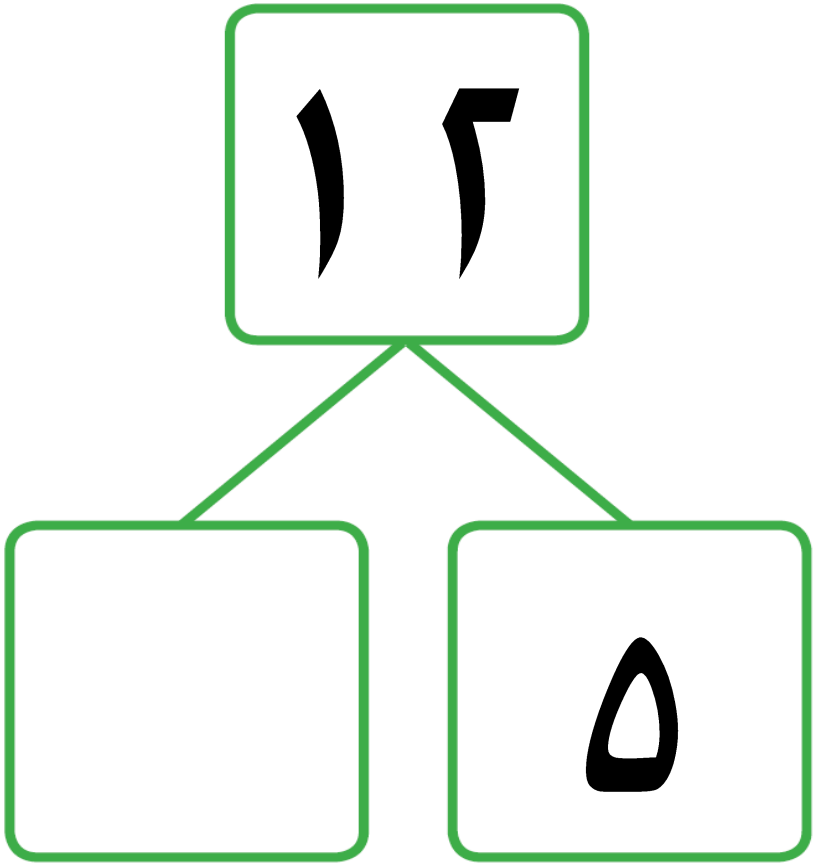

استكمل رسم العناصر بحسب العدد الموضح رمزه

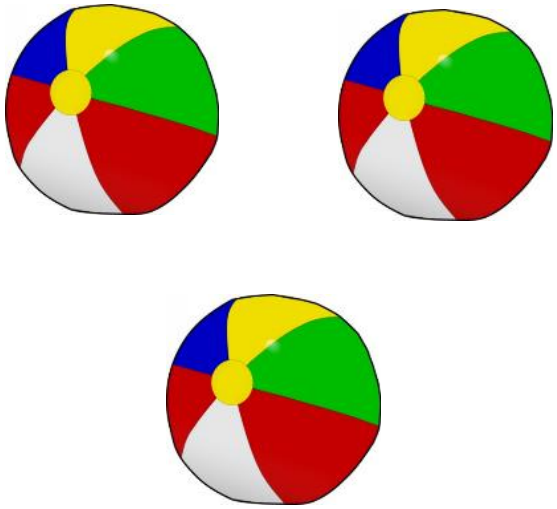

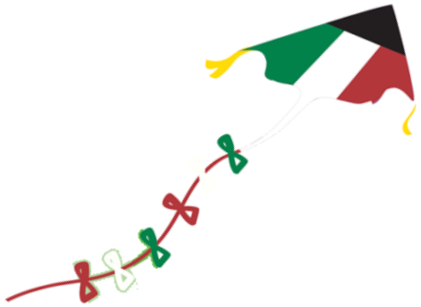

١٢

استكمل رسم العناصر بحسب العدد الموضح رمزه

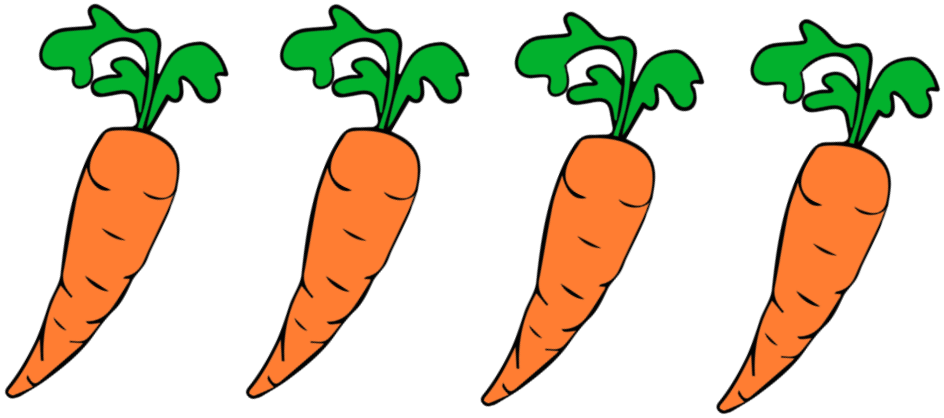

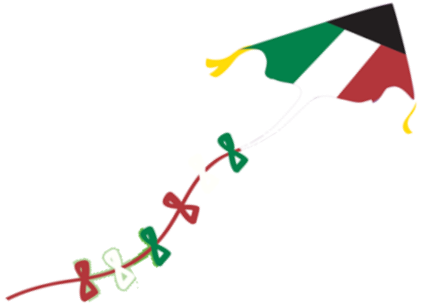

١٢

• مراجعة الوحدة الثالثة

بند (٣-١٠)

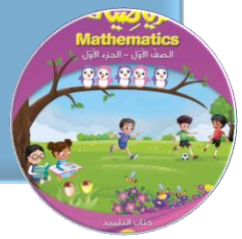

عد ثم اكتب رمز العدد

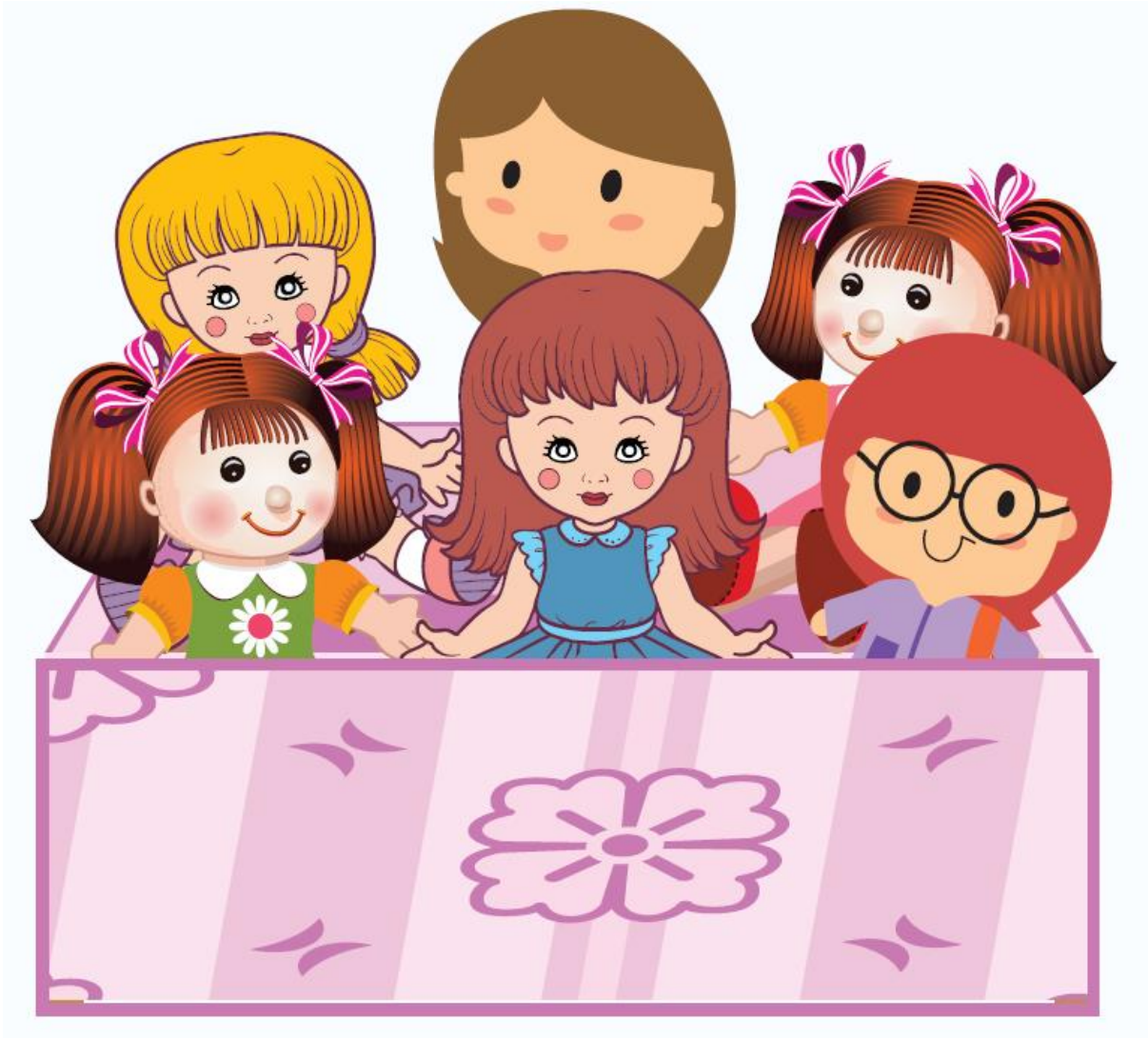

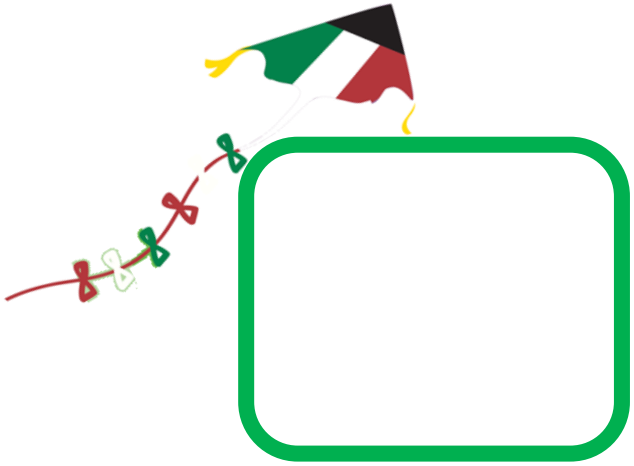

عد ثم اكتب رمز العدد

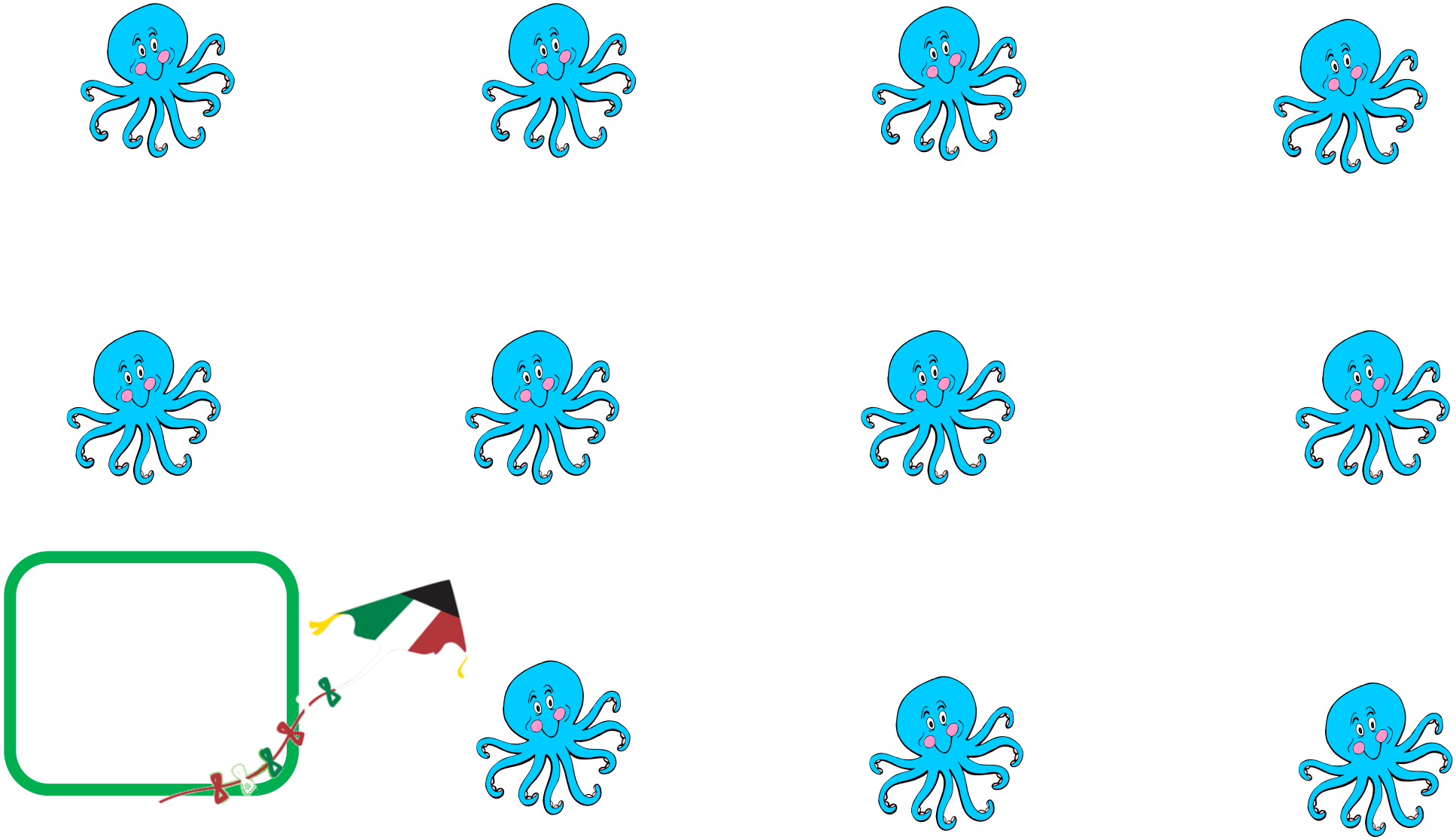

حوط رمز العدد المناسب

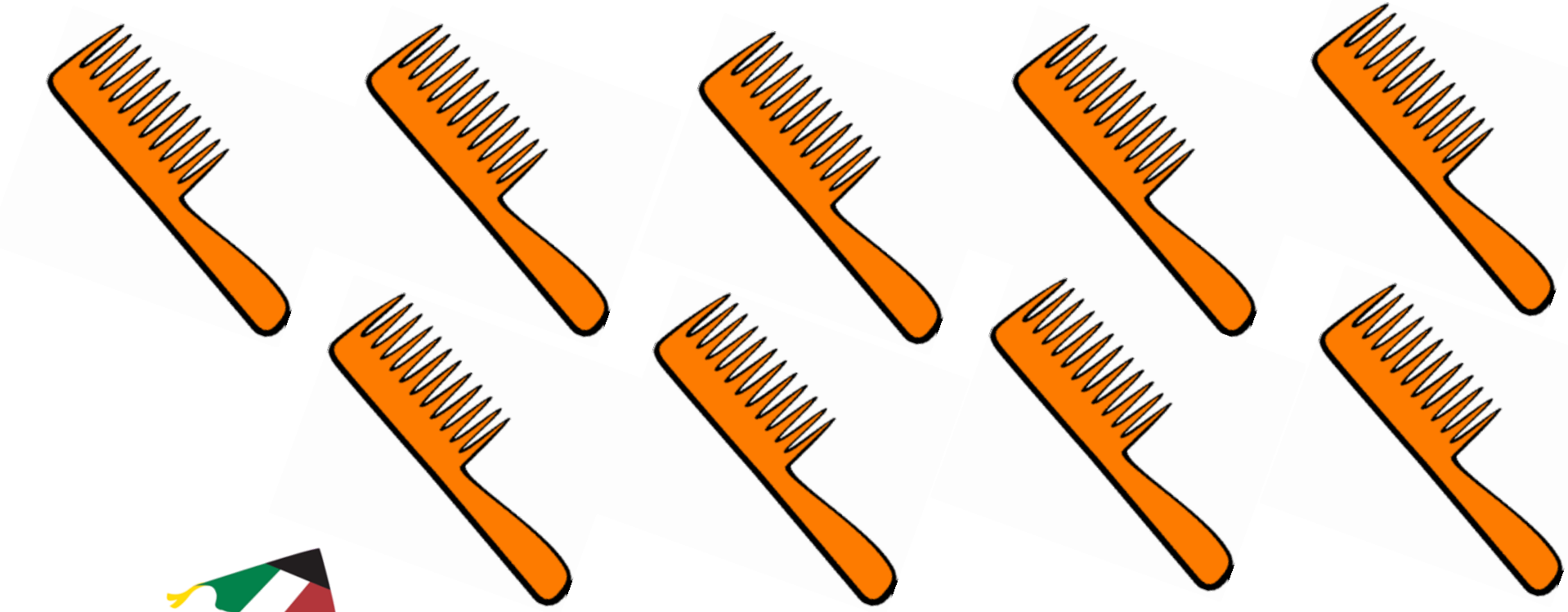

٦ ٨ ٩

حوط رمز العدد المناسب

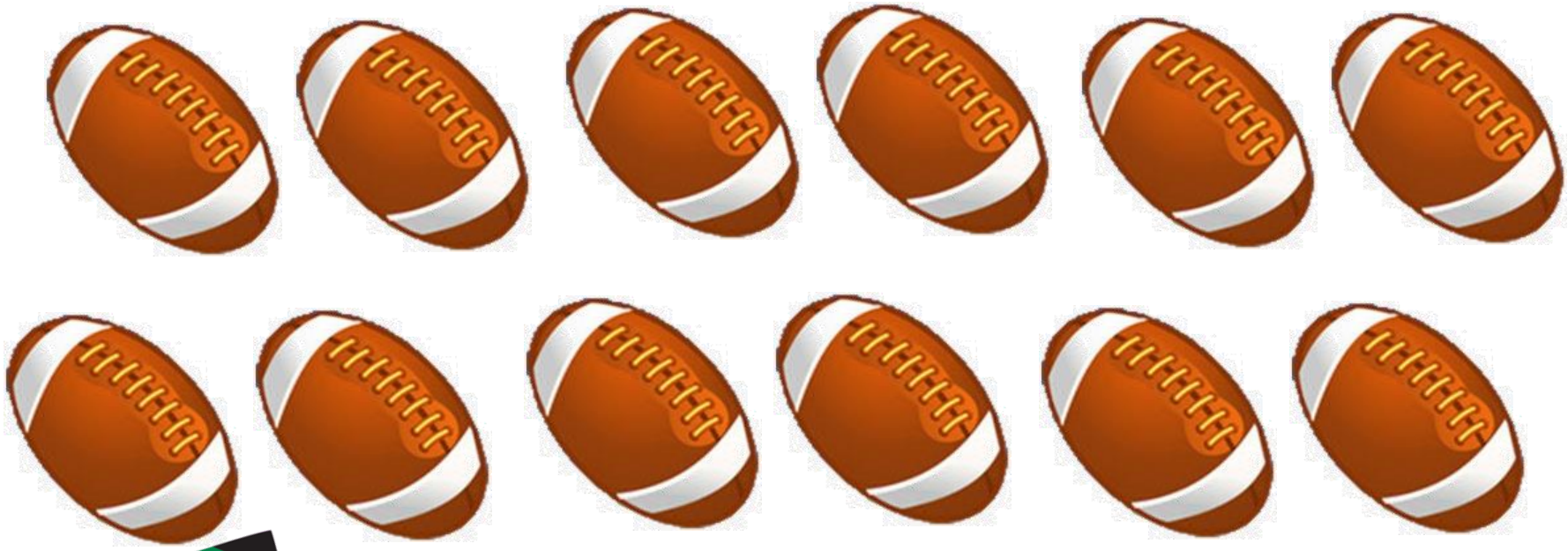

١٢ ١١ ١٠

أكمل. حدد موقع الأعداد من ٠ إلى ١٢ على خط الأعداد

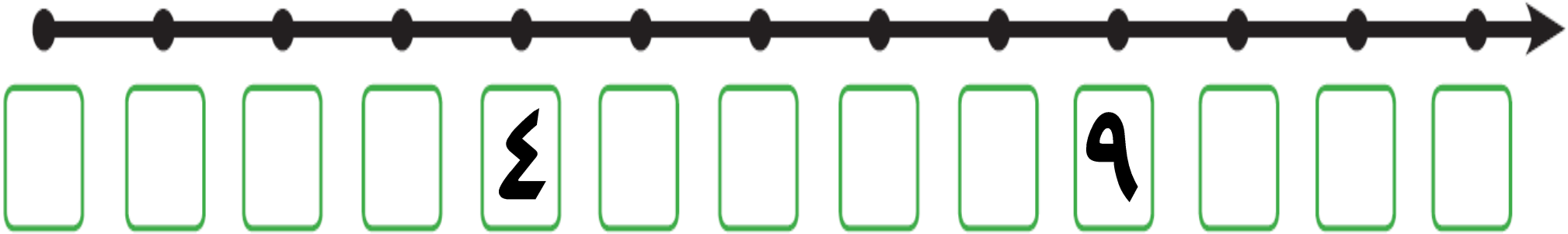

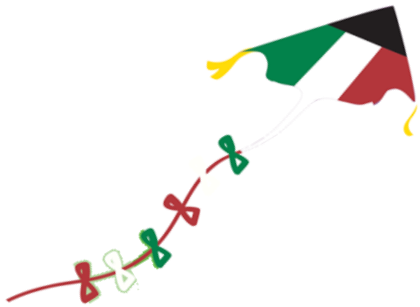

استكمل رسم العناصر بحسب العدد الموضح رمزه

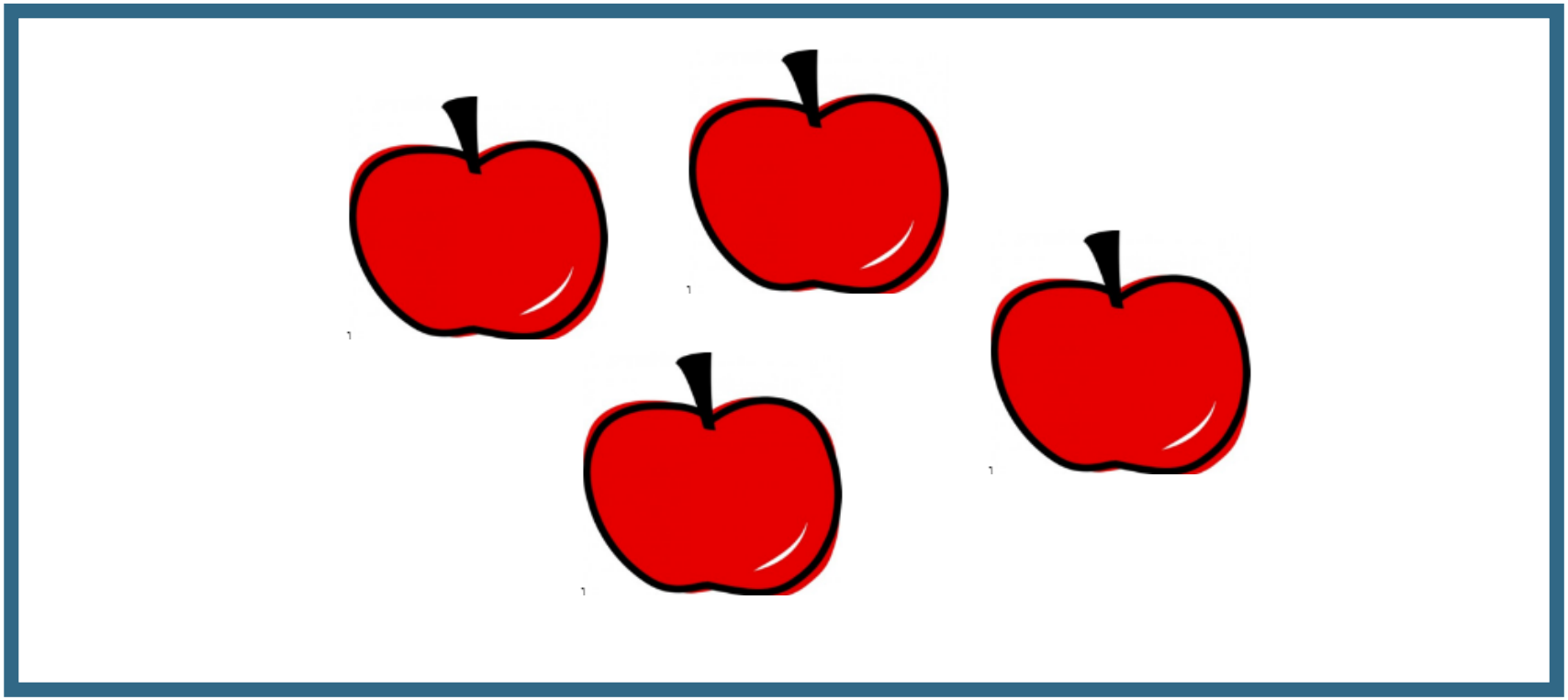

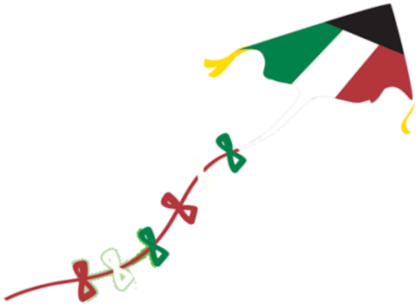

٧

استكمل رسم العناصر بحسب العدد الموضح رمزه

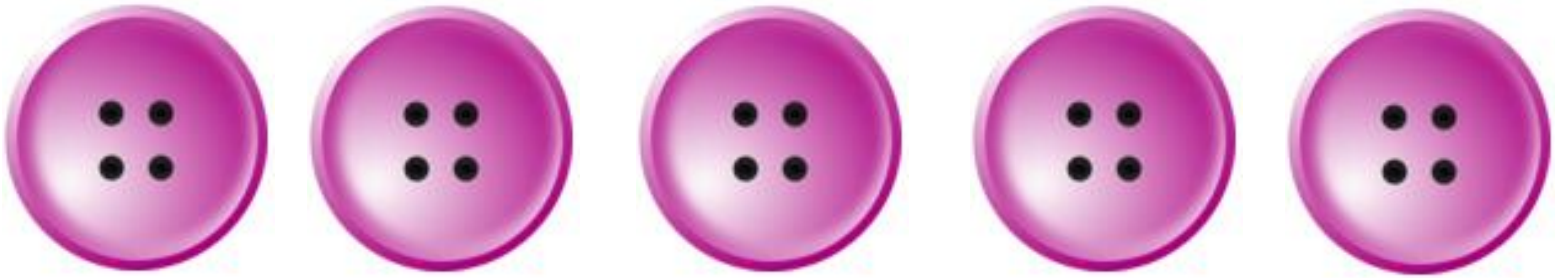

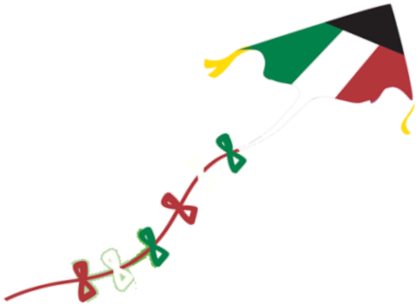

١١

استخدم ● ● لإيجاد طرق

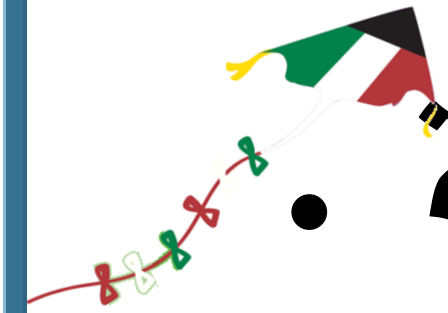

لتكوين الأعداد التالية .

٨	١٠	١٢

قارن . اكتب رمز العلاقة المناسب < أو > أو =

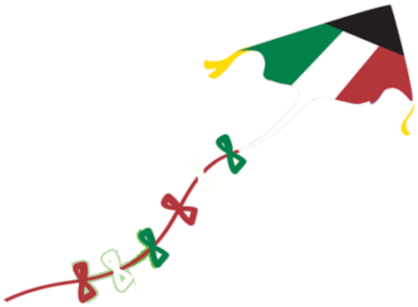

١٠ ○ ١٢

٩ ○ ٦