Grade 1
Longest and Shortest

For more such worksheets visit www.edugain.com

Answer the questions

(1)

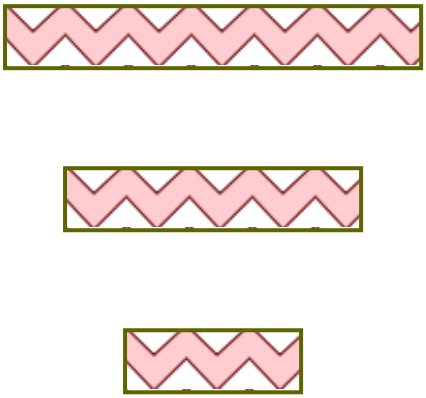

Circle the longest tape.

(2)

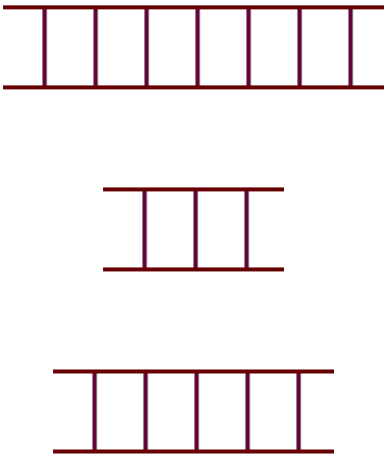

Circle the shortest ladder.

Copyright 2019 www.edugain.com Personal use only. Commercial use is strictly prohibited.

(3)

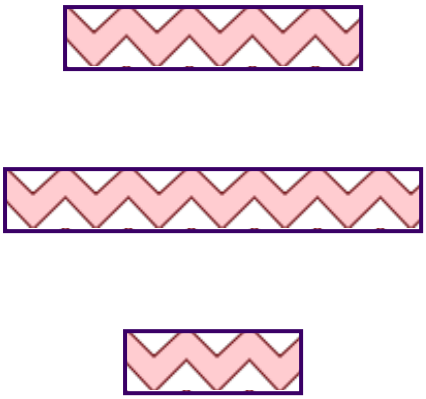

Circle the shortest tape.

(4)

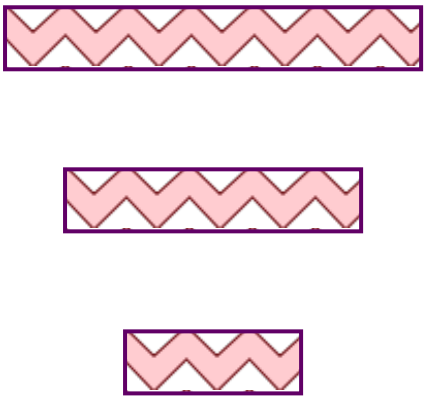

Circle the shortest tape.

Copyright 2019 www.edugain.com Personal use only. Commercial use is strictly prohibited.

(5)

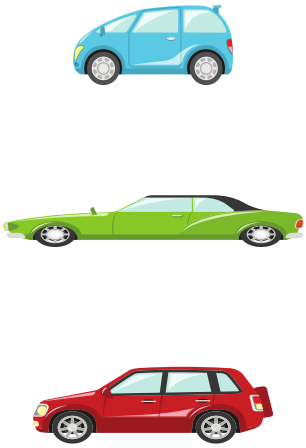

Circle the shortest car.

(6)

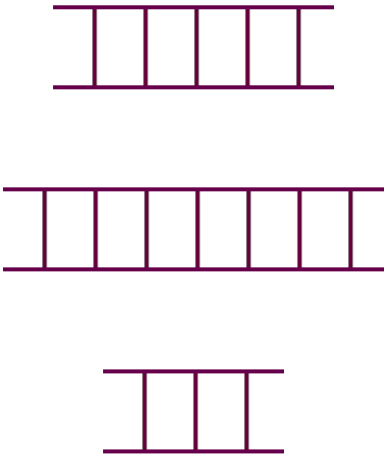

Circle the shortest ladder.

Copyright 2019 www.edugain.com Personal use only. Commercial use is strictly prohibited.

(7)

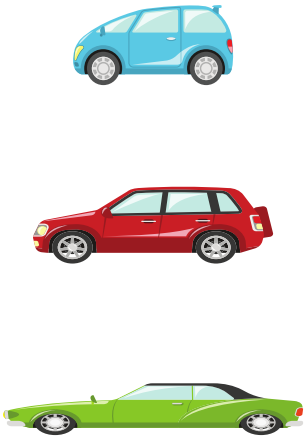

Circle the shortest car.

(8)

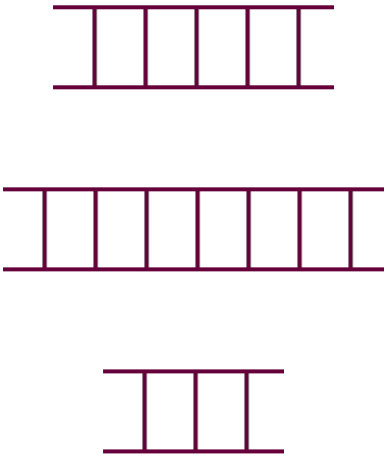

Circle the longest ladder.

Copyright 2019 www.edugain.com Personal use only. Commercial use is strictly prohibited.

(9)

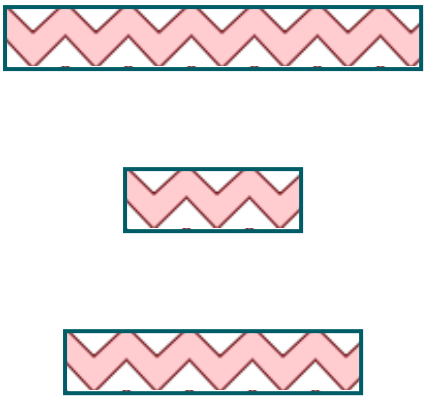

Circle the longest tape.

(10)

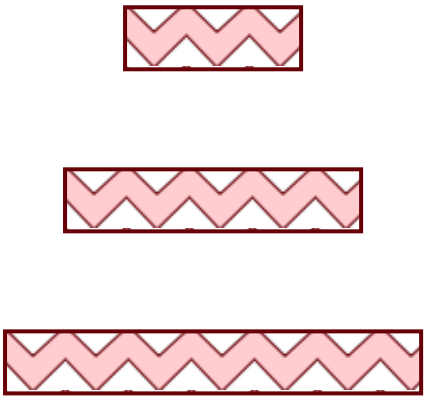

Circle the shortest tape.

© 2019 Edugain (www.edugain.com).
All Rights Reserved

Many more such worksheets can be generated at www.edugain.com

Answers

(1) 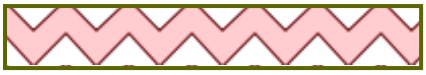

Step 1

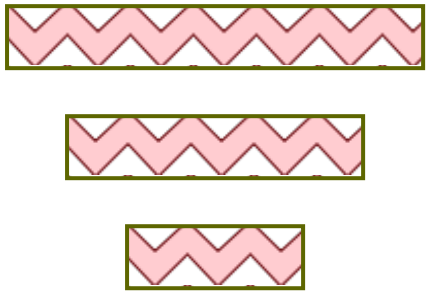

Look at the tapes arranged below:

Longest

Shortest

Step 2

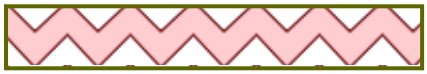

We can see this is the longest tape:

(2) 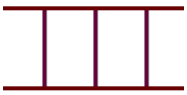

Step 1

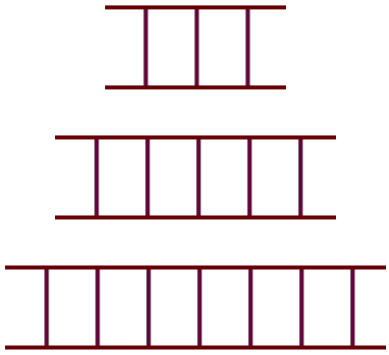

Look at the ladders arranged below:

Shortest

Longest

Step 2

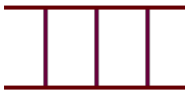

We can see this is the shortest ladder:

Copyright 2019 www.edugain.com Personal use only. Commercial use is strictly prohibited.

(3) 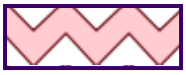

Step 1

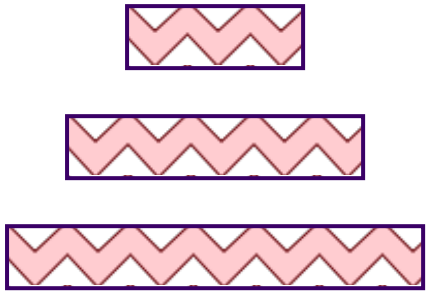

Look at the tapes arranged below:

Step 2

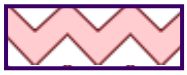

We can see this is the shortest tape:

(4) 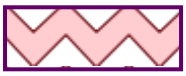

Step 1

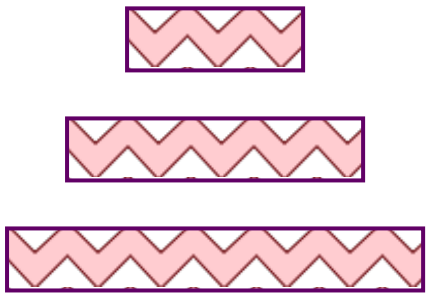

Look at the tapes arranged below:

Step 2

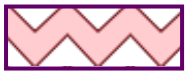

We can see this is the shortest tape:

Copyright 2019 www.edugain.com Personal use only. Commercial use is strictly prohibited.

(5) 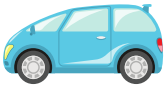

Step 1

Look at the cars arranged below:

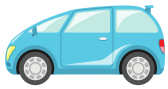

Shortest

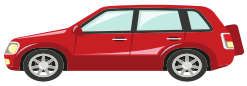

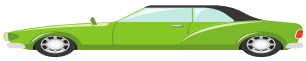

Longest

Step 2

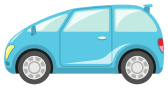

We can see this is the shortest car:

(6) 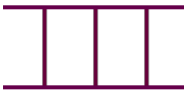

Step 1

Look at the ladders arranged below:

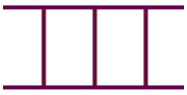

Shortest

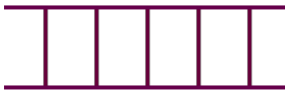

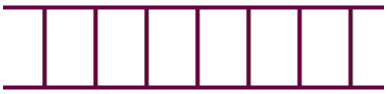

Longest

Step 2

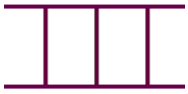

We can see this is the shortest ladder:

Copyright 2019 www.edugain.com Personal use only. Commercial use is strictly prohibited.

(7) 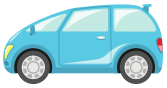

Step 1

Look at the cars arranged below:

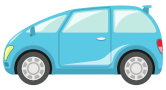

Shortest

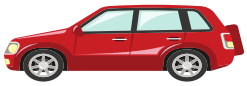

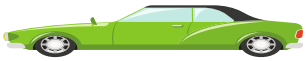

Longest

Step 2

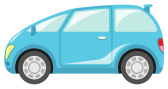

We can see this is the shortest car:

(8) 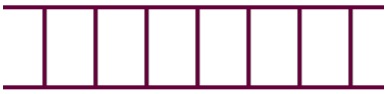

Step 1

Look at the ladders arranged below:

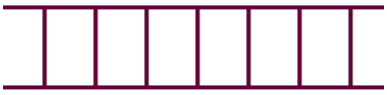

Longest

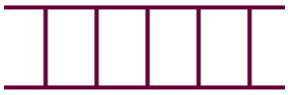

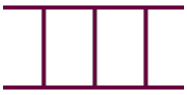

Shortest

Step 2

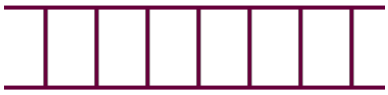

We can see this is the longest ladder:

Copyright 2019 www.edugain.com Personal use only. Commercial use is strictly prohibited.

(9) 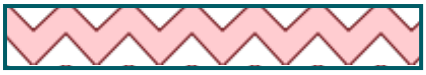

Step 1

Look at the tapes arranged below:

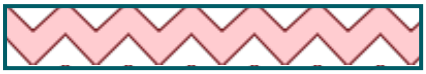

Longest

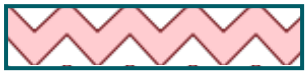

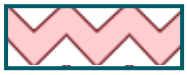

Shortest

Step 2

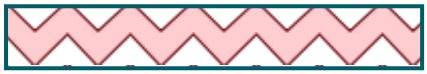

We can see this is the longest tape:

(10) 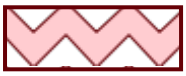

Step 1

Look at the tapes arranged below:

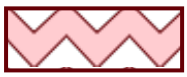

Shortest

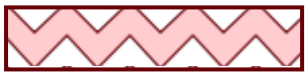

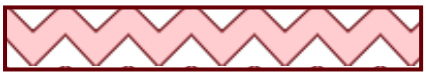

Longest

Step 2

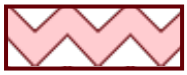

We can see this is the shortest tape:

Copyright 2019 www.edugain.com Personal use only. Commercial use is strictly prohibited.